10 & Some More

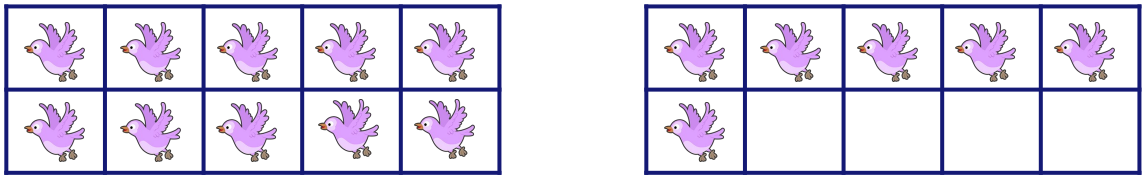

Count the objects in the frames and write the correct number.

There are 10 and ____ more birds.

There are ____ birds in all.

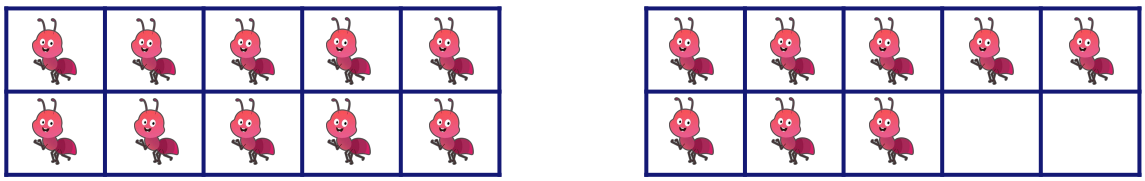

There are 10 and ____ more ants.

There are ____ ants in all.

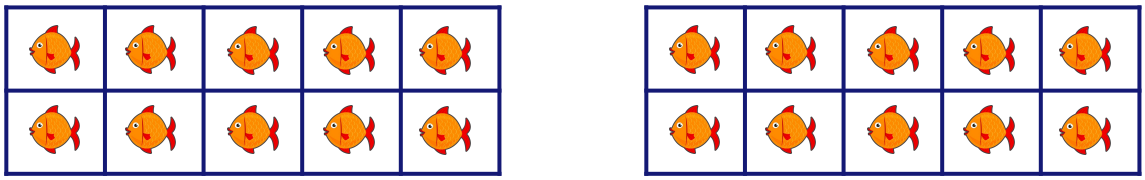

There are 10 and ____ more fish.

There are ____ fish in all.