Add Using Place Value Chart

Represent the numbers on the place value chart and find the sum.

812 + 5 = ☐

	Hundreds	Tens	Ones
812			
7			
	☐ hundreds	☐ tens	☐ ones

365 + 4 = ☐

	Hundreds	Tens	Ones
365			
4			
	☐ hundreds	☐ tens	☐ ones