Let's Add the Dots

Count the number of dots on the dice and complete the addition sentence.

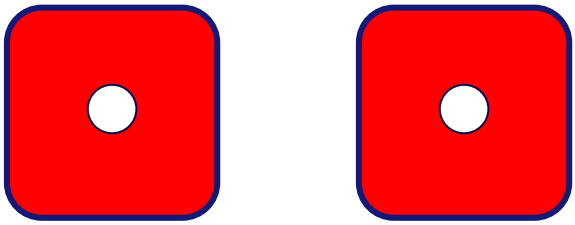

1 + ☐ = ☐

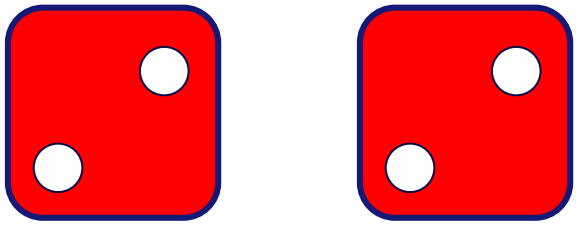

☐ + 2 = ☐

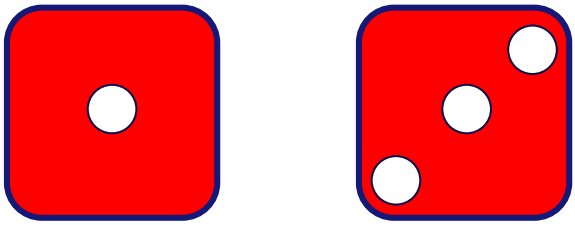

1 + ☐ = ☐

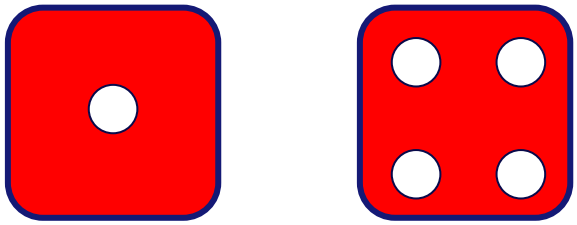

☐ + 4 = ☐

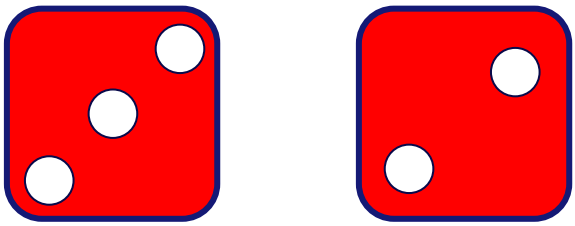

3 + ☐ = ☐

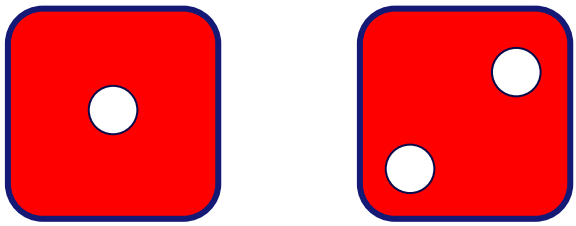

☐ + ☐ = ☐