NAME

SplashLearn

Add with 10 using 10-frames

Find the sum using the 10-frames.

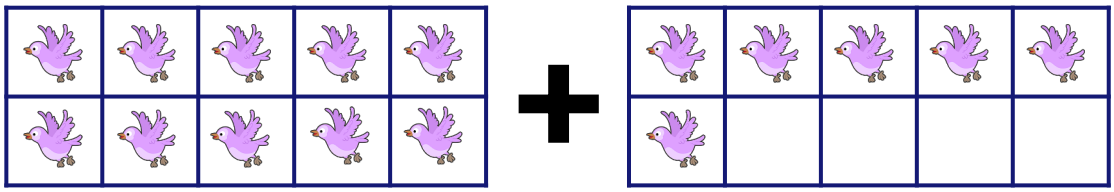

10 + 6 = ☐

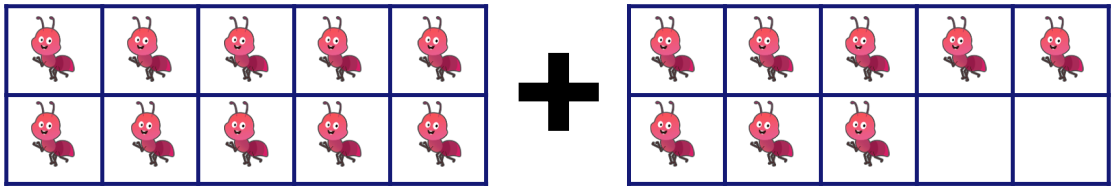

10 + 8 = ☐

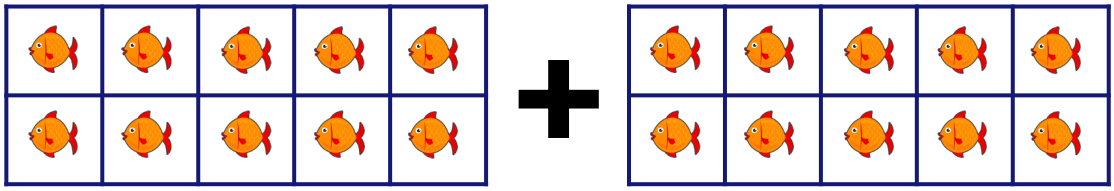

10 + 10 = ☐

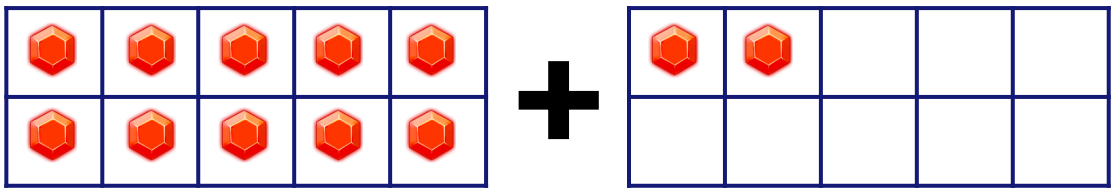

10 + 2 = ☐