Draw More Dots

Draw more dots using red color on the ladybug's second wing to match the addition sentence and then fill in the blanks.

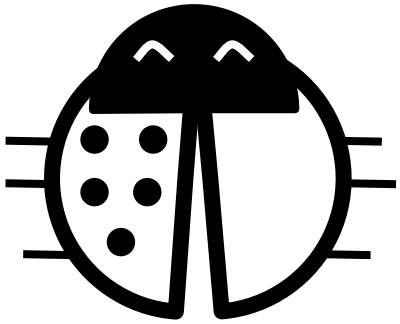

5 + ☐ = 8

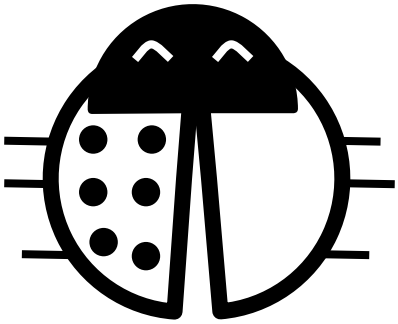

6 + ☐ = 8

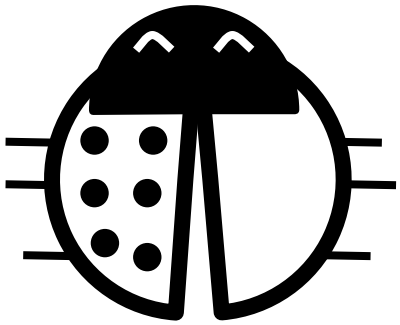

6 + ☐ = 9

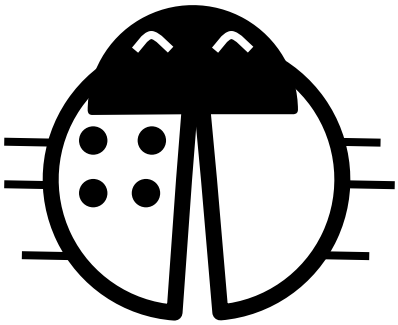

4 + ☐ = 9

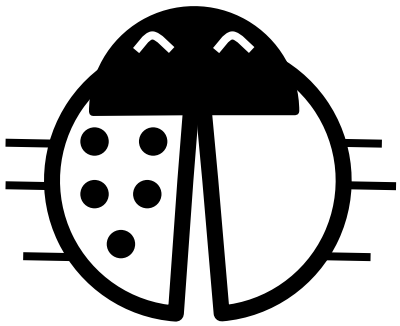

5 + ☐ = 10

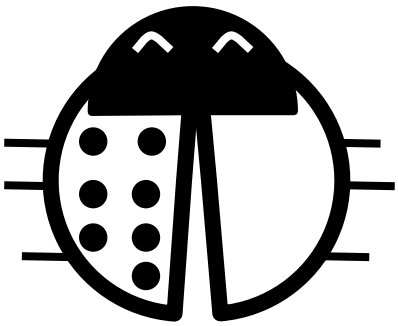

7 + ☐ = 10