NAME _____

SplashLearn

Choose the Mixed Number Model

Choose the correct representation of the given mixed number from the given options.

Which of these represents $1\frac{1}{2}$?

☐ 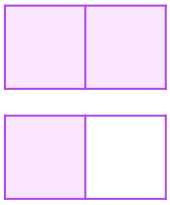

☐ 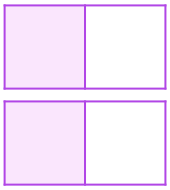

Which of these represents $2\frac{1}{3}$?

☐ 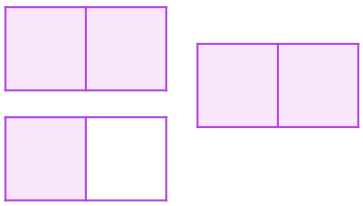

☐ 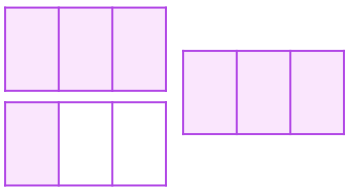

Which of these represents $1\frac{2}{3}$?

☐ 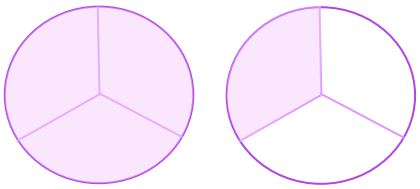

☐ 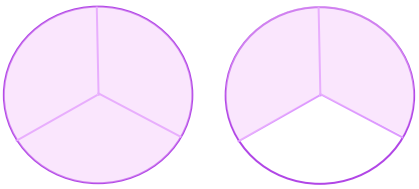

Which of these represents $1\frac{4}{8}$?

☐ 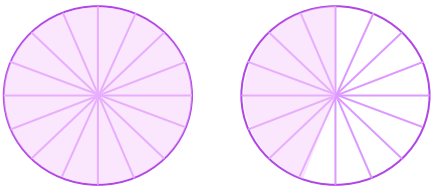

☐ 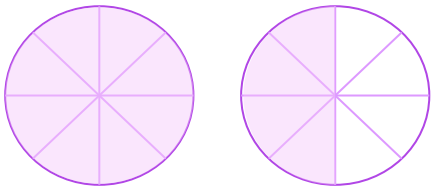