NAME

SplashLearn

Color and Add

Color the space objects and write the addition sentences.

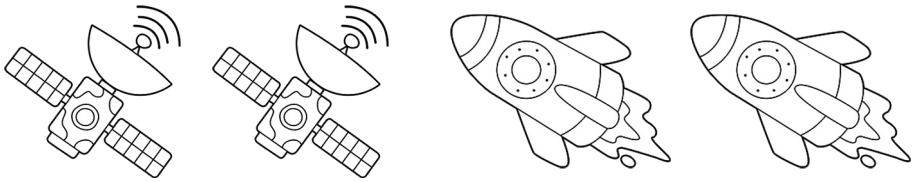

2 + 2 = ☐

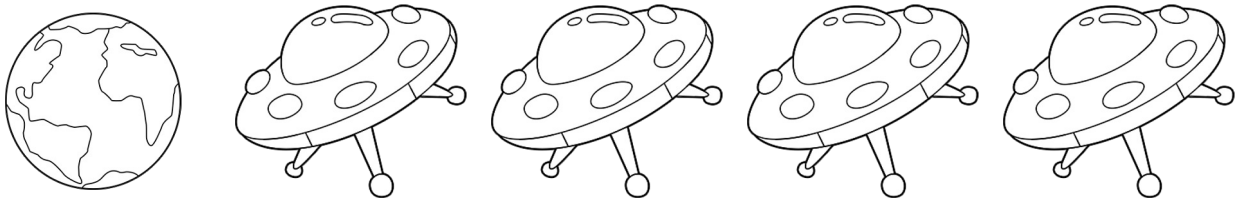

☐ + ☐ = ☐

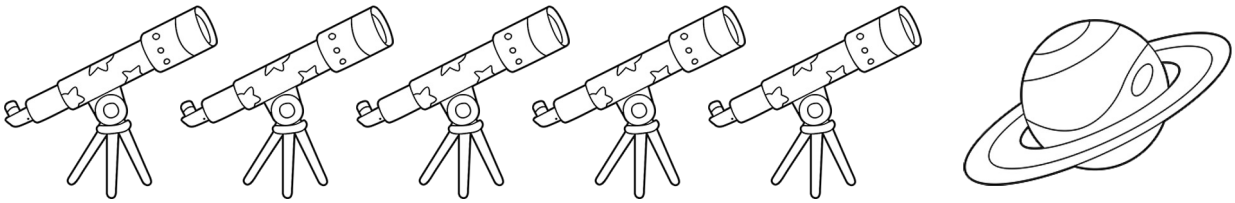

☐ + ☐ = ☐