NAME

SplashLearn

Color and Add

Color the vehicles and write the addition sentences.

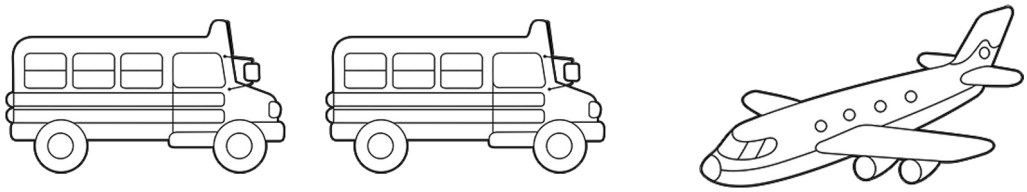

2 + 1 = ☐

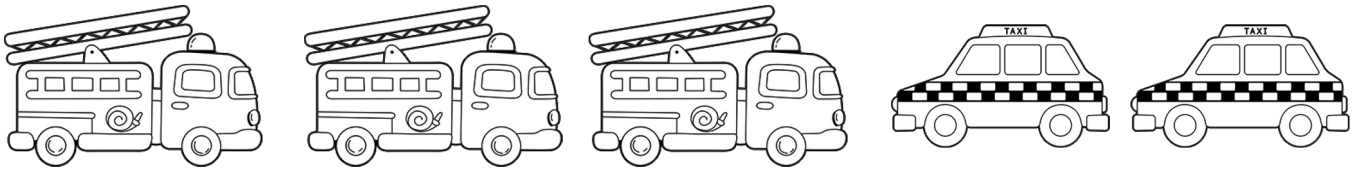

☐ + ☐ = ☐

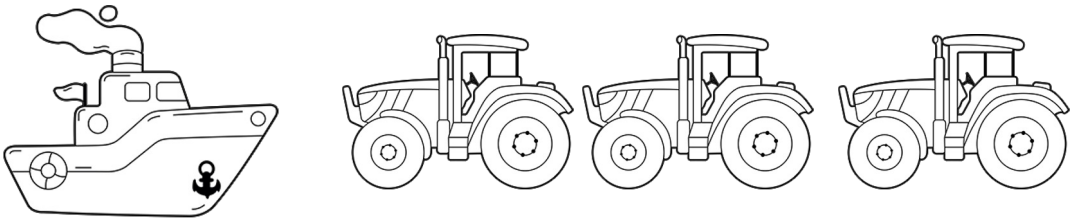

☐ + ☐ = ☐