NAME _____

SplashLearn

Compare Decimals Using Models

Write the decimal number represented by the model and then compare using <,> or =.

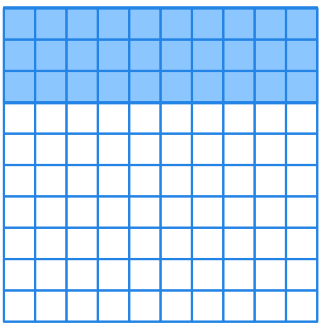

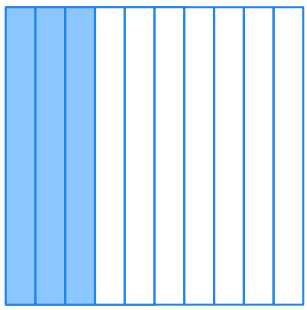

_____ _____

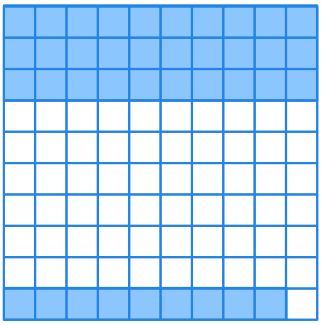

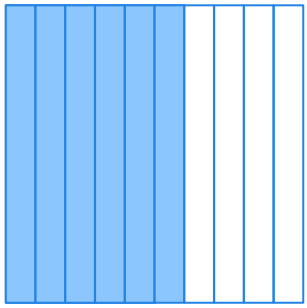

_____ _____

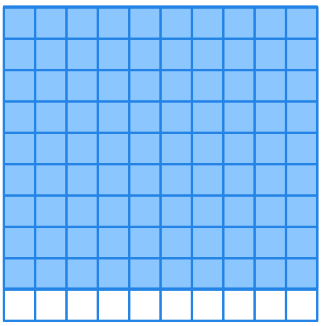

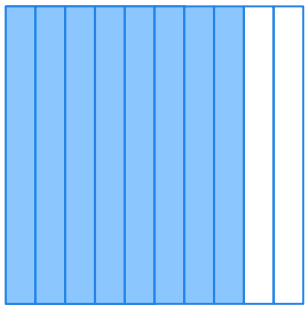

_____ _____