# Sides and Angles

Count and write the number of sides and angles each shape has.

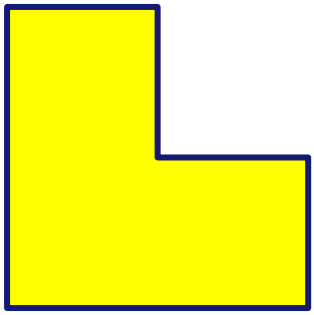

_____ sides and _____ angles.

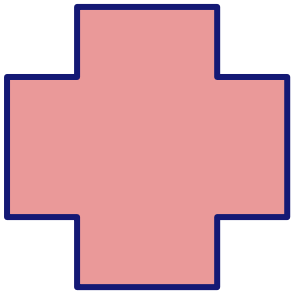

_____ sides and _____ angles.

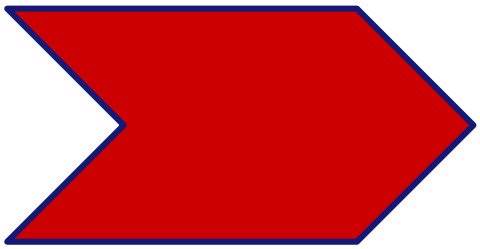

_____ sides and _____ angles.

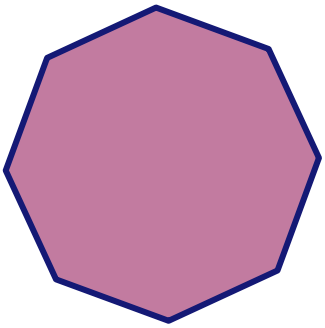

_____ sides and _____ angles.

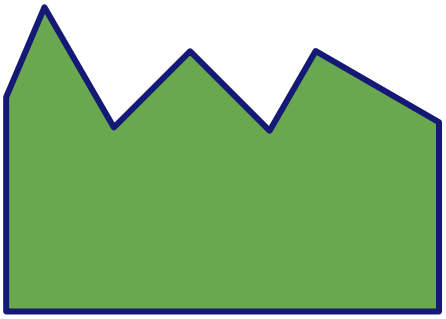

_____ sides and _____ angles.

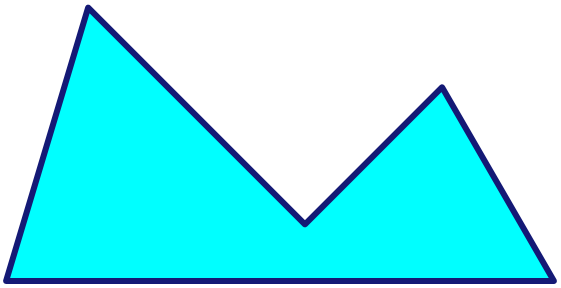

_____ sides and _____ angles.