Groups of 10

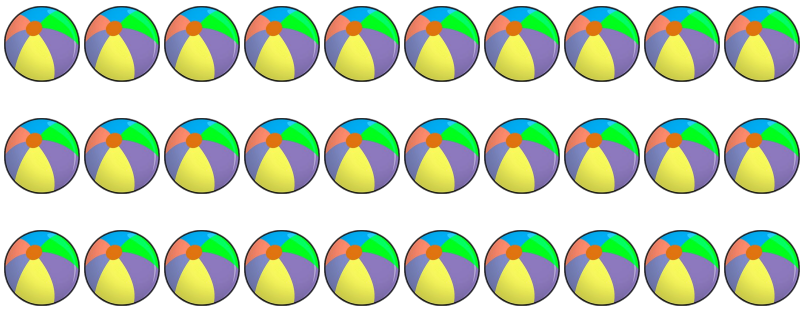

In the pictures shown, there are 10 objects in each line. Count and write the total number of objects in the box.

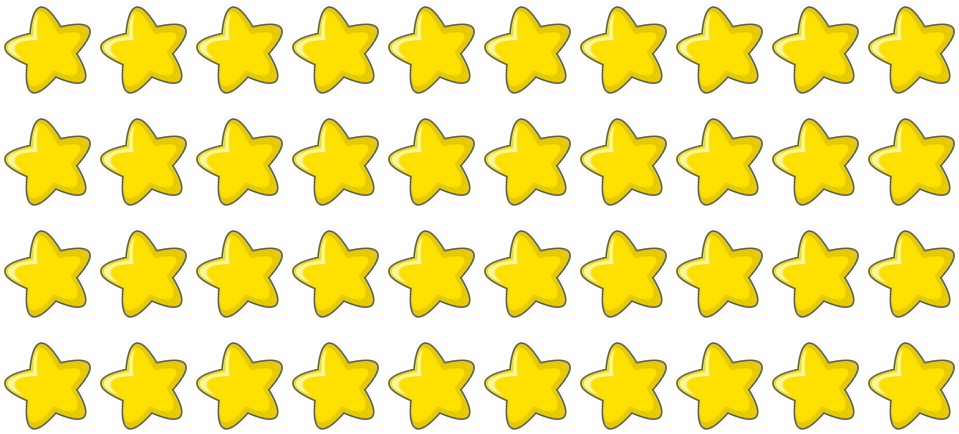

How many balls?

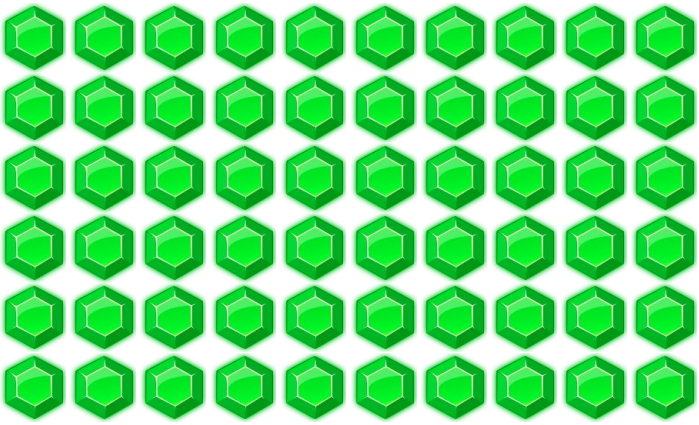

How many stars?

How many gems?