How Many Are There?

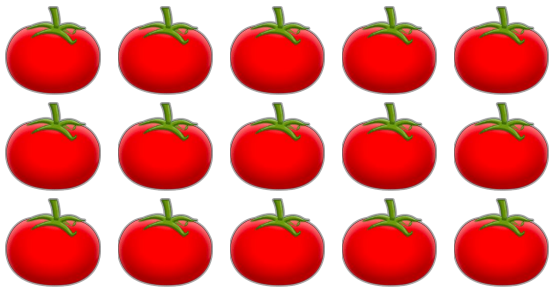

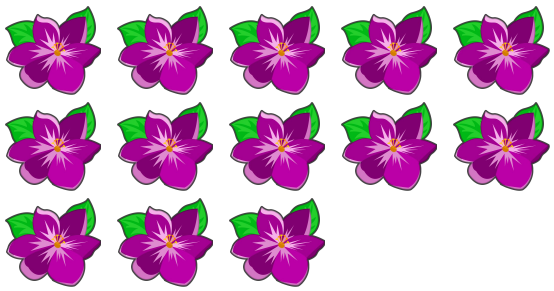

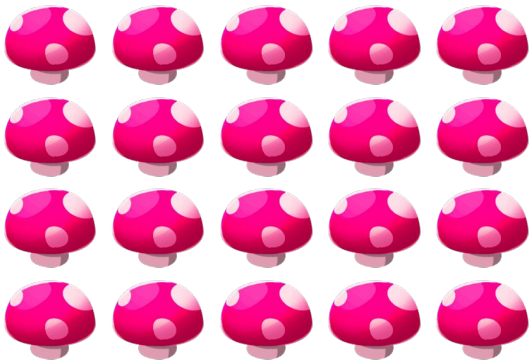

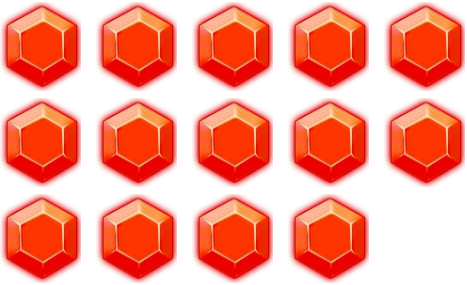

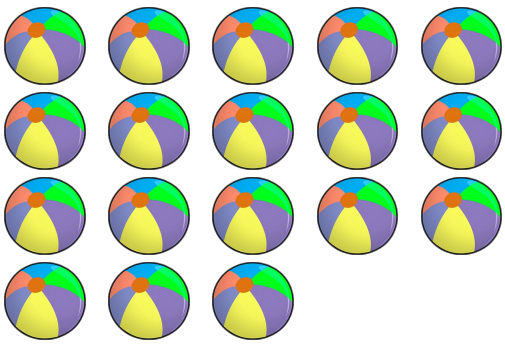

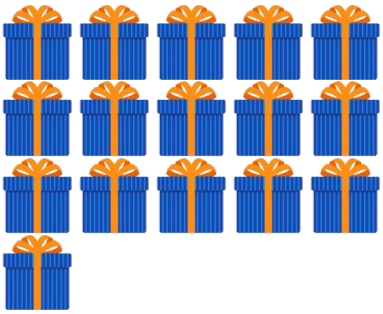

Count the objects and write the correct number.