Count the Dots

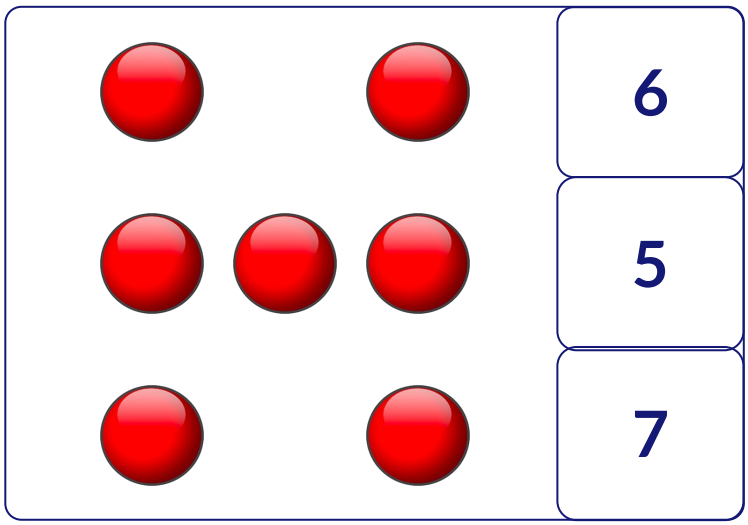

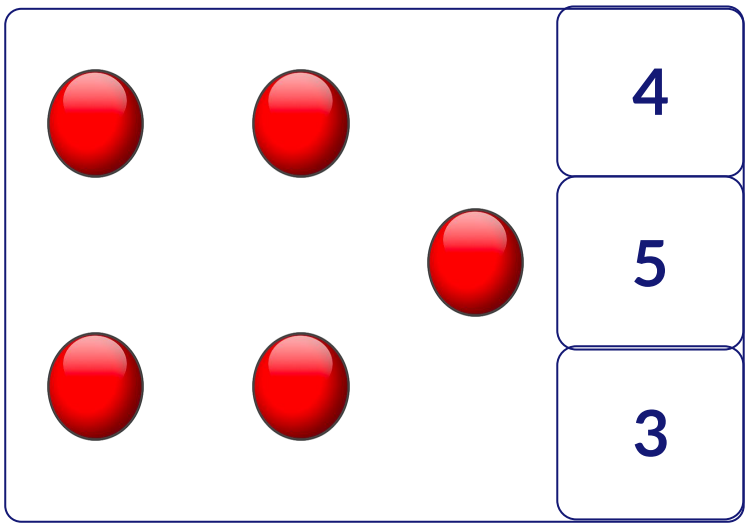

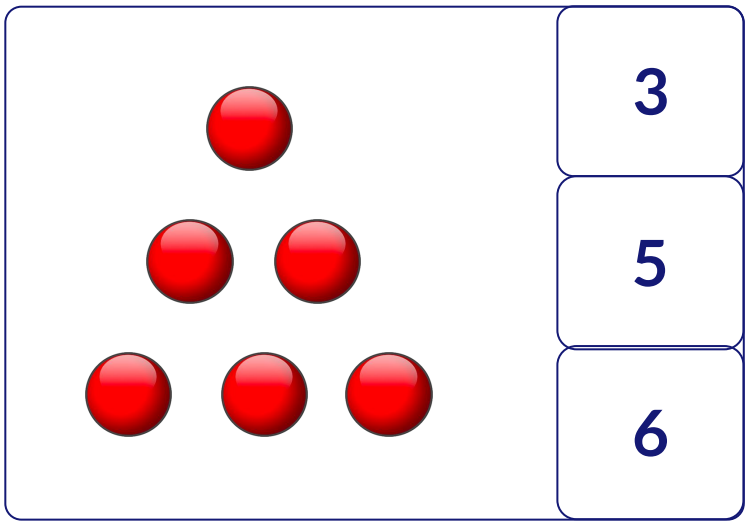

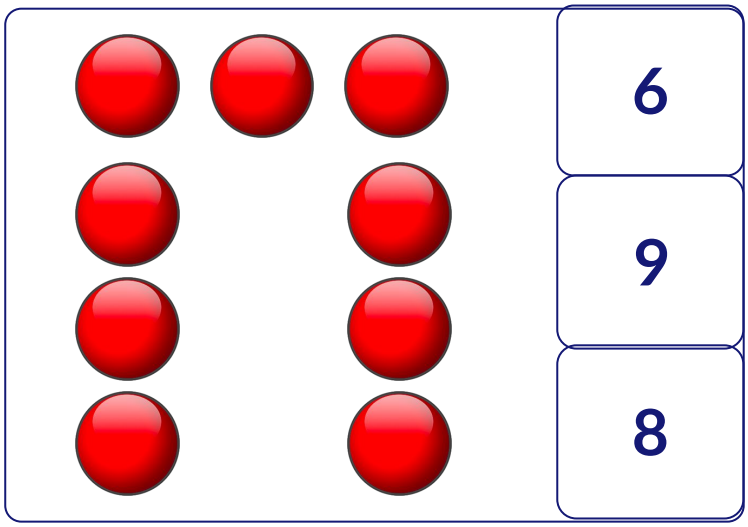

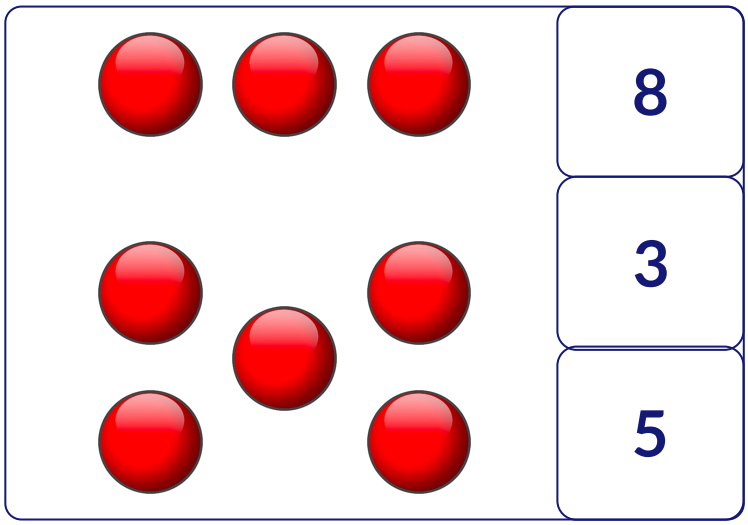

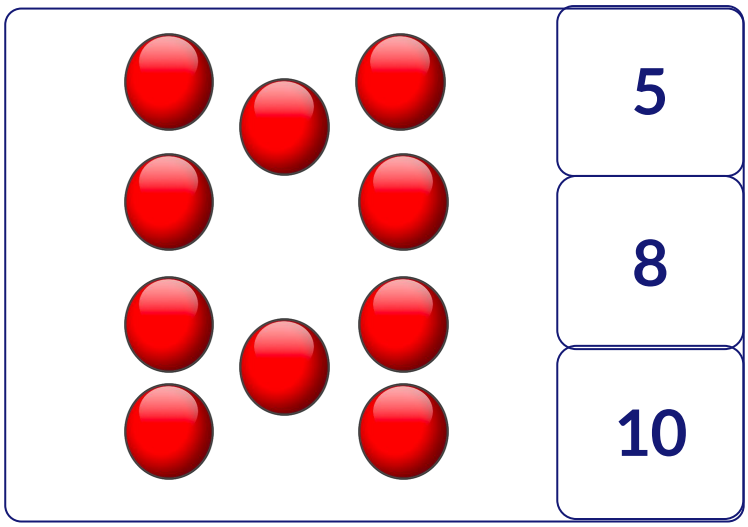

Circle the correct number of dots shown.