Counting Objects

Circle the correct group of pictures.

Circle the group of 4 fish.

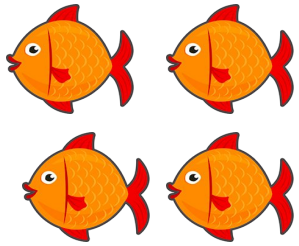

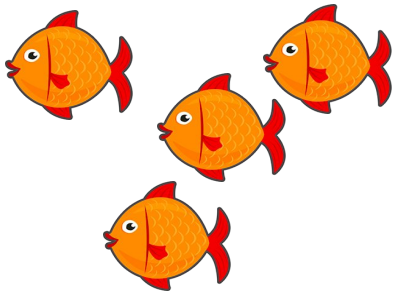

Circle the group of 5 birds.

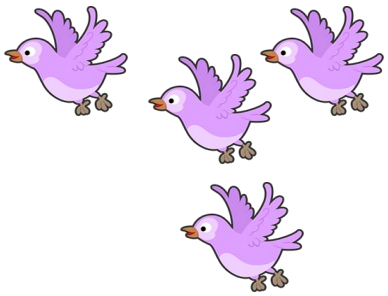

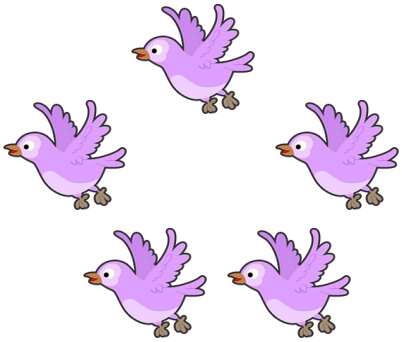

Circle the group of 6 balloons.

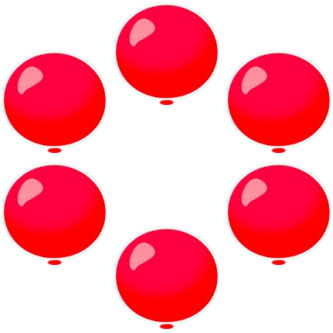

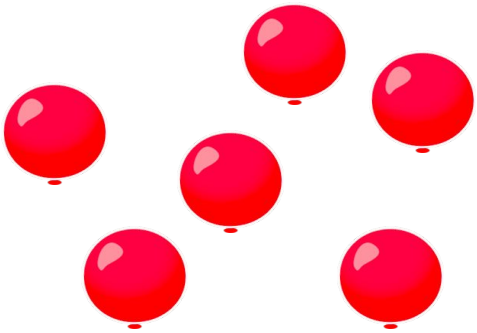