Counting Objects

Count the number of objects and write the correct number.

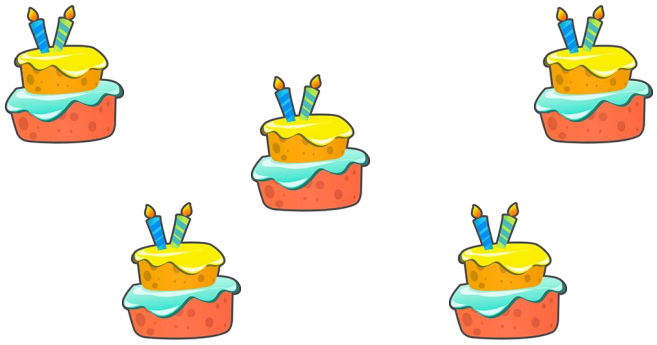

____5____ cakes

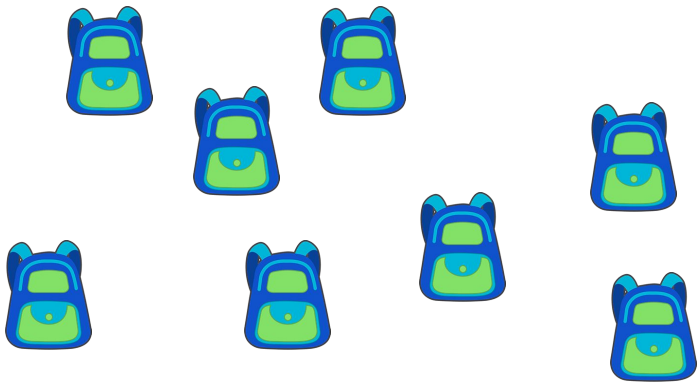

_____ school bags

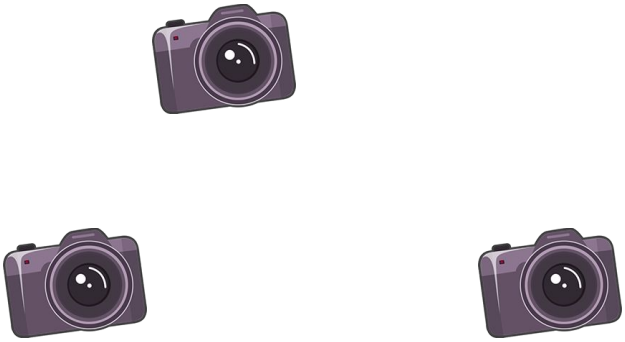

_____ cameras

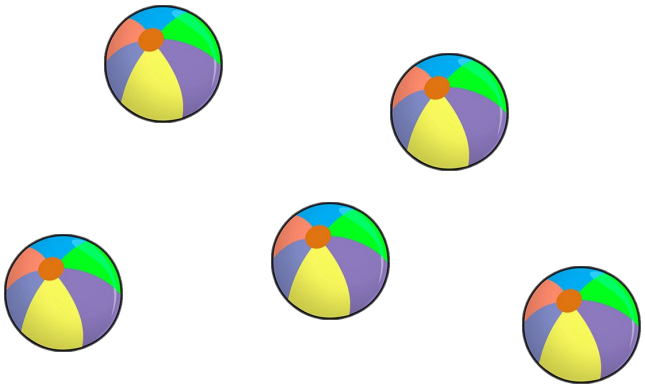

_____ balls

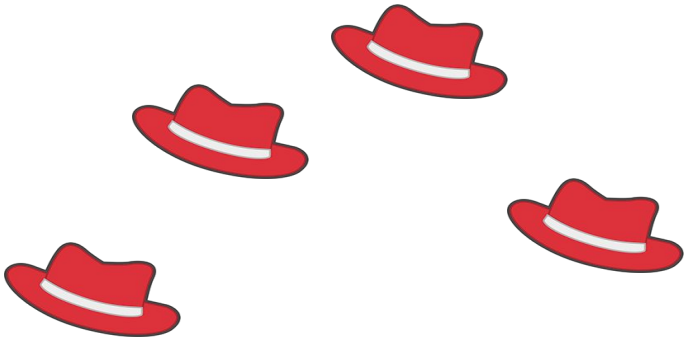

_____ hats

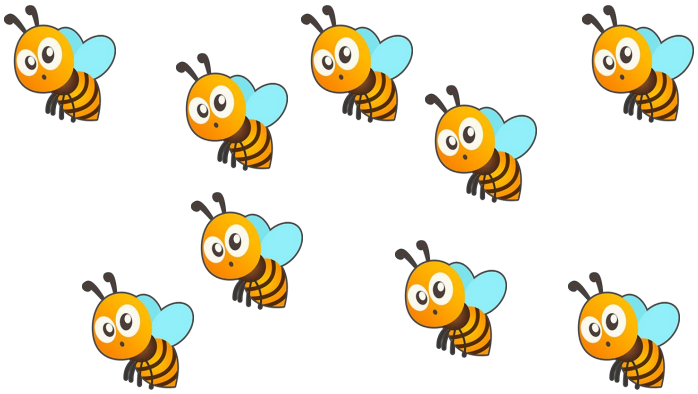

_____ bees