NAME _____

SplashLearn

Counting Sequence within 3

Fill the missing number to complete the sequence.

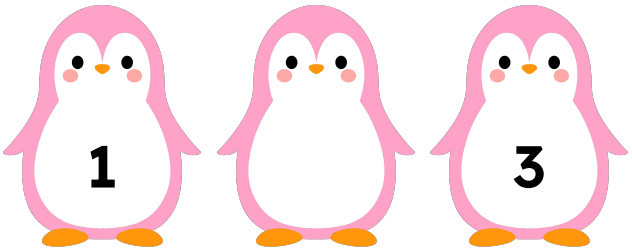

What comes after 1?

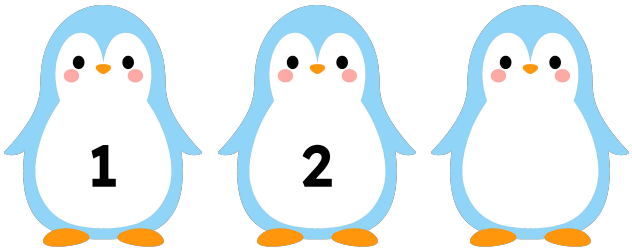

What comes after 2?

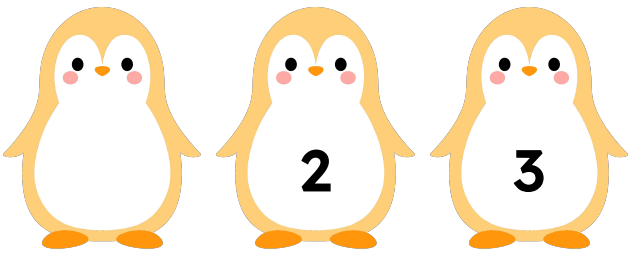

What comes before 2?

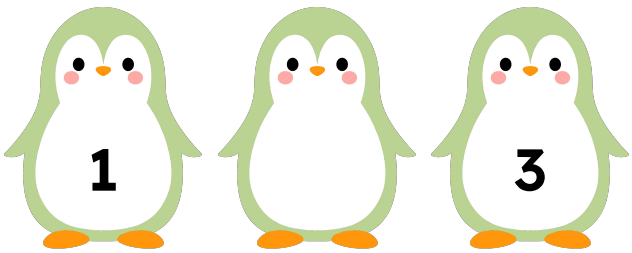

What comes before 3?