Let's Count Using 10-Frames

Count the objects in the frames and write the correct number.

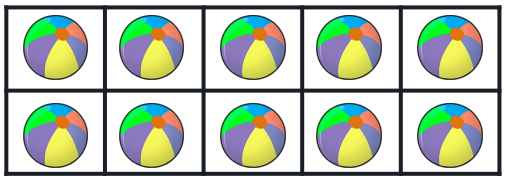

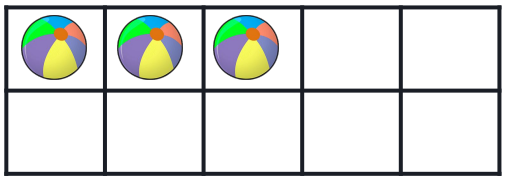

There are _____ **balls.**

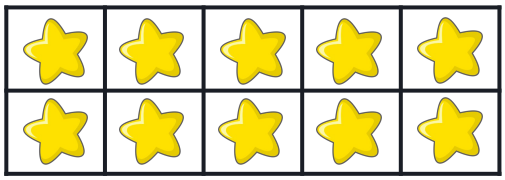

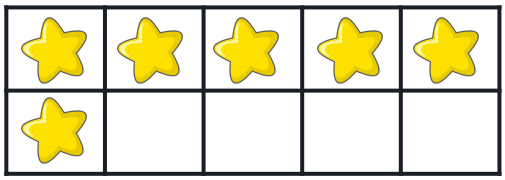

There are _____ **stars.**

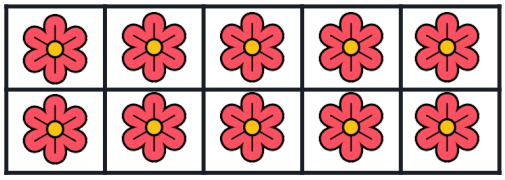

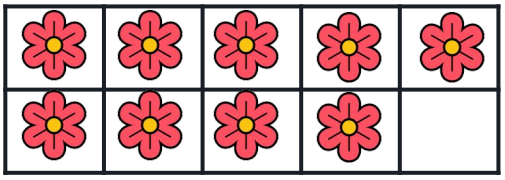

There are _____ **marbles.**