NAME

SplashLearn

Compare Decimals Using Models

For each of the following questions, write a decimal number smaller than the number the model represents.

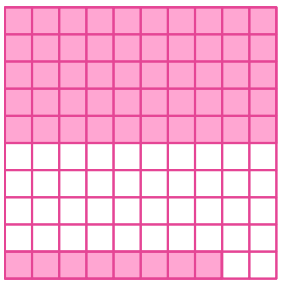

>

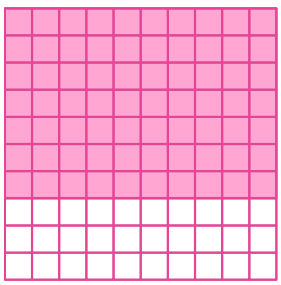

>

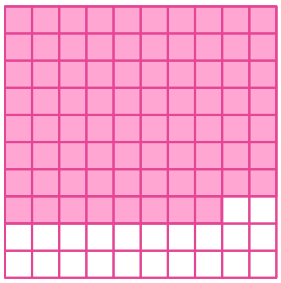

>

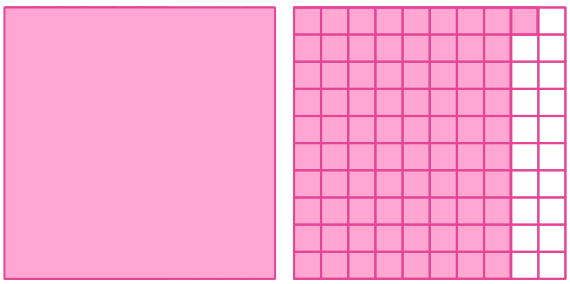

>