NAME _____

SplashLearn

How Much Heavier

Complete the statements for each pair of objects.

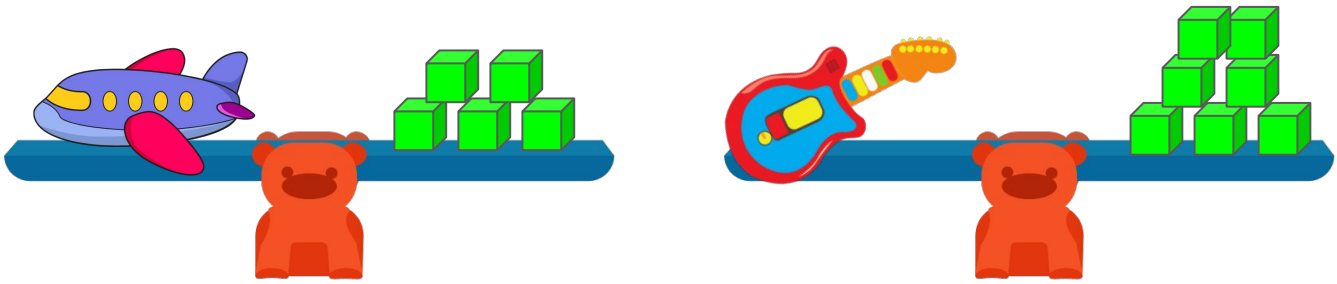

The guitar weighs ____ blocks more than the toy plane.

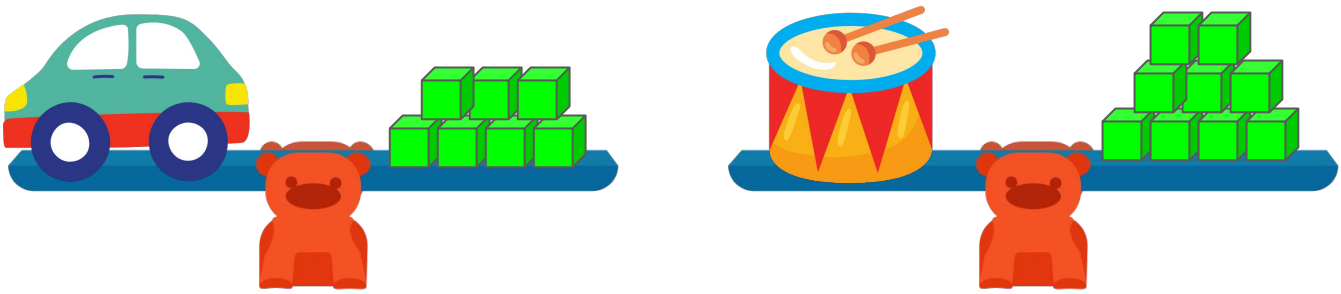

The drum weighs ____ blocks more than the toy car.

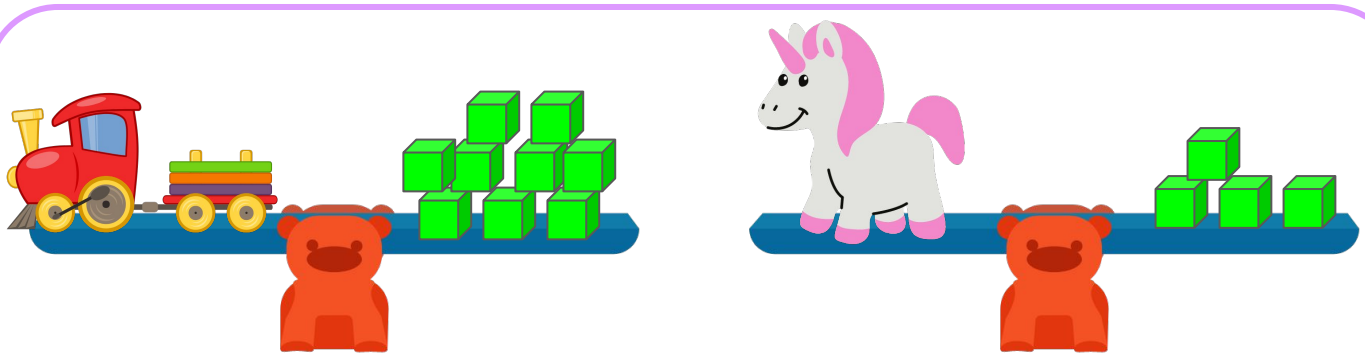

The toy train weighs ____ blocks more than the unicorn.