NAME

SplashLearn

Area of Animal Figures!

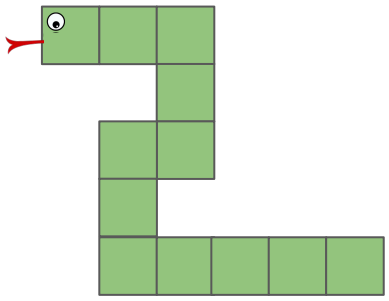

These animal figures are created using unit squares. Identify the animal and find the area of each figure.

Animal:

Area:

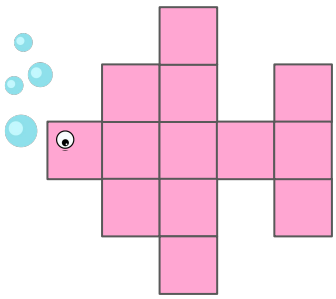

Animal:

Area:

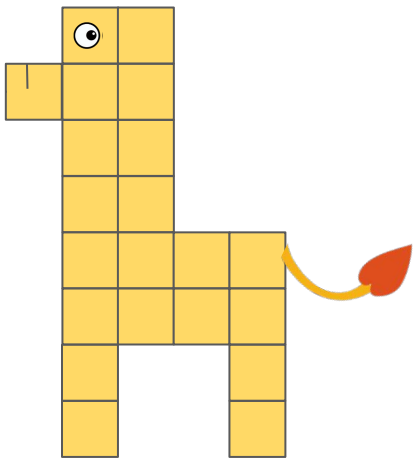

Animal:

Area: