NAME _____

SplashLearn

Perimeter of Irregular Shapes

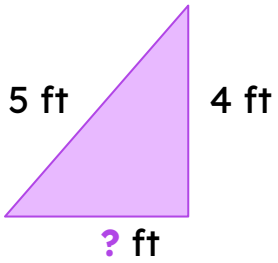

Find the missing side length of polygons.

Perimeter = 12 ft

Missing Side = _____

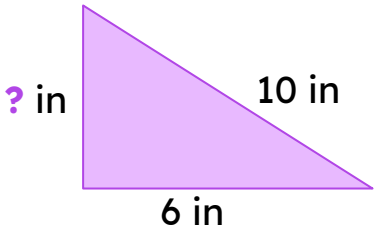

Perimeter = 24 in

Missing Side = _____

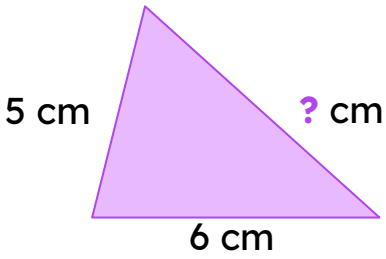

Perimeter = 18 cm

Missing Side = _____

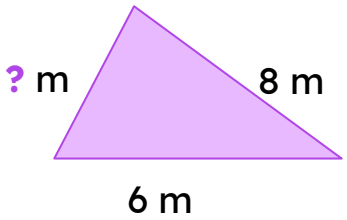

Perimeter = 19 m

Missing Side = _____

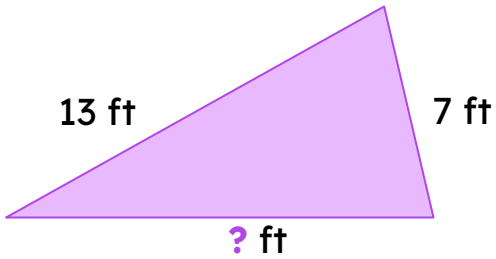

Perimeter = 30 ft

Missing Side = _____

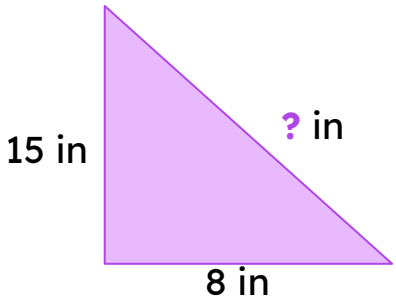

Perimeter = 40 in

Missing Side = _____