NAME

SplashLearn

Perimeter of Animal Figures!

These animal figures are created using unit squares.

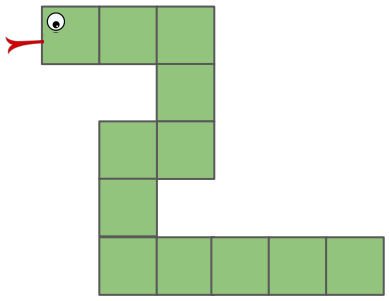

Identify the animal and find the perimeter of each figure.

Animal:

Perimeter:

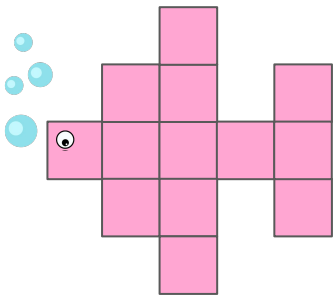

Animal:

Perimeter:

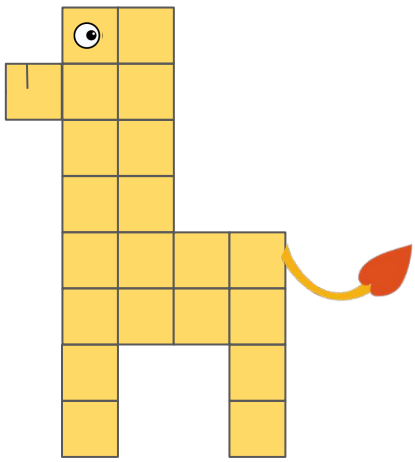

Animal:

Perimeter: