Add Using Place Value Chart

Represent the numbers on the place value chart to find the sum.

423 + 53 = ☐

	Hundreds	Tens	Ones
423			
53			
	☐ hundreds	☐ tens	☐ ones

114 + 670 = ☐

	Hundreds	Tens	Ones
114			
670			
	☐ hundreds	☐ tens	☐ ones