Hidden Numbers

Find the missing number and complete the number sentence.

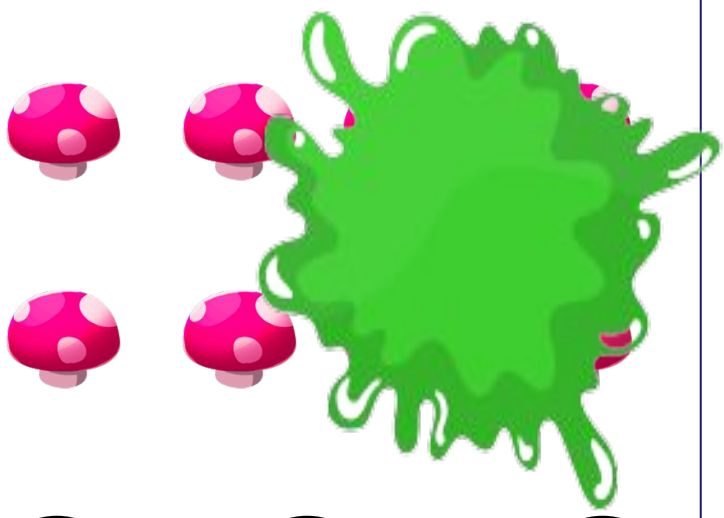

4 and ◯ make 8

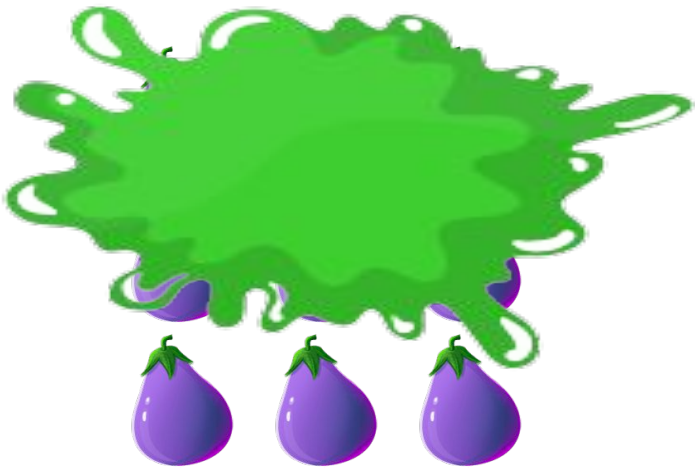

3 and ◯ make 9

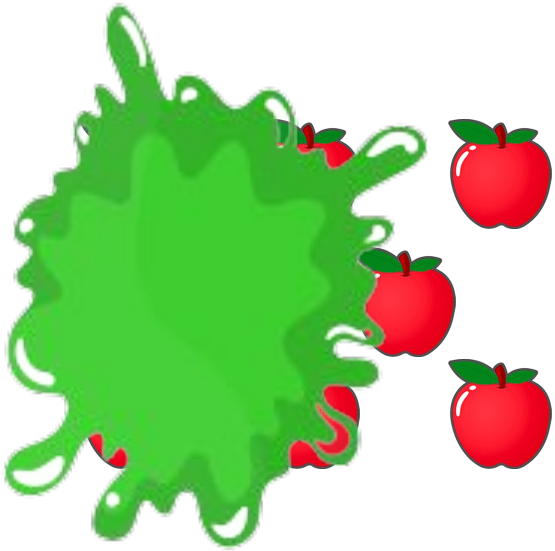

3 and ◯ make 7

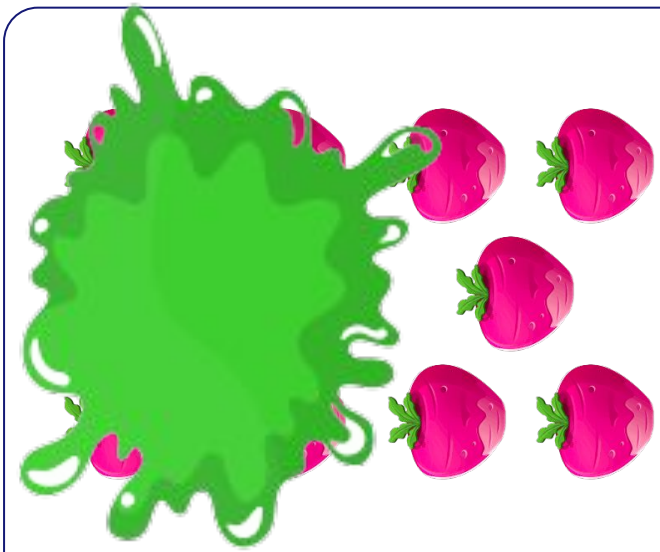

5 and ◯ make 10