Hour and Minute Hand

Look at the position of the hands in each clock and answer the questions.

1

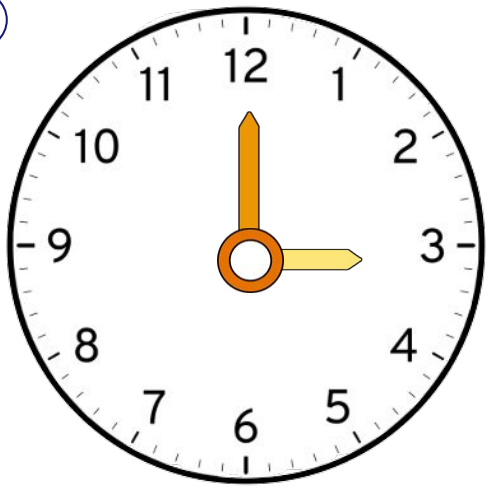

Hour hand is at

Minute hand is at

2

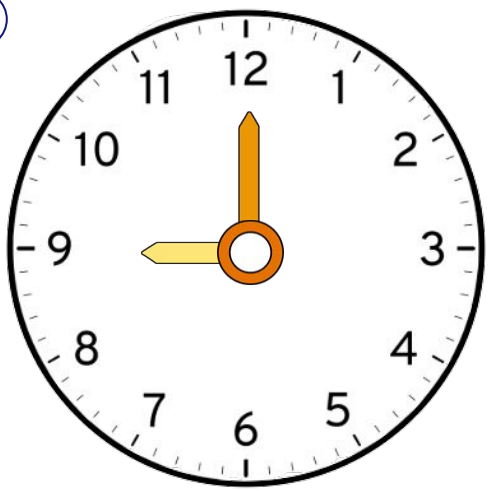

Hour hand is at

Minute hand is at

3

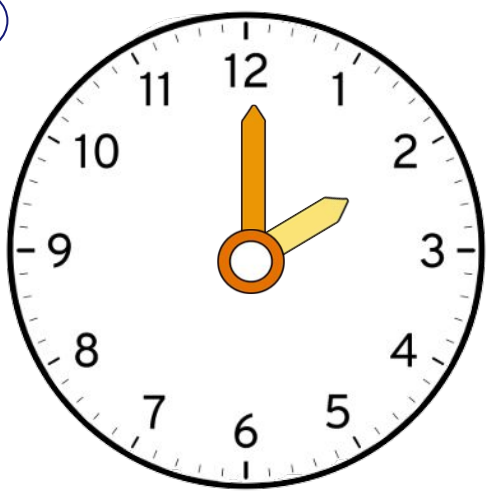

Hour hand is at

Minute hand is at