Corners and Sides

Trace the shapes on the dotted line and write the number of corners and sides they have.

Name	Shape	Number of Sides	Number of Corners
Circle	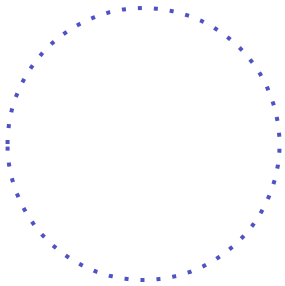		
Rectangle	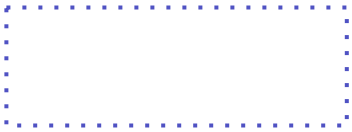		
Triangle	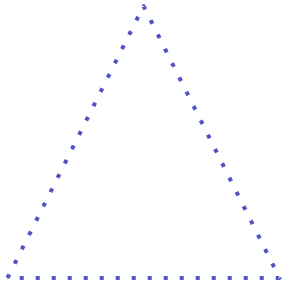		
Square	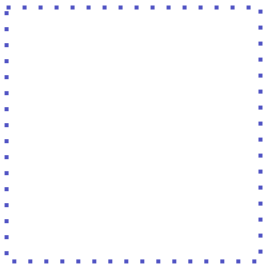		