Halves and Quarters

Circle all the shapes that match the clue.

Clue: One of my halves is shaded.

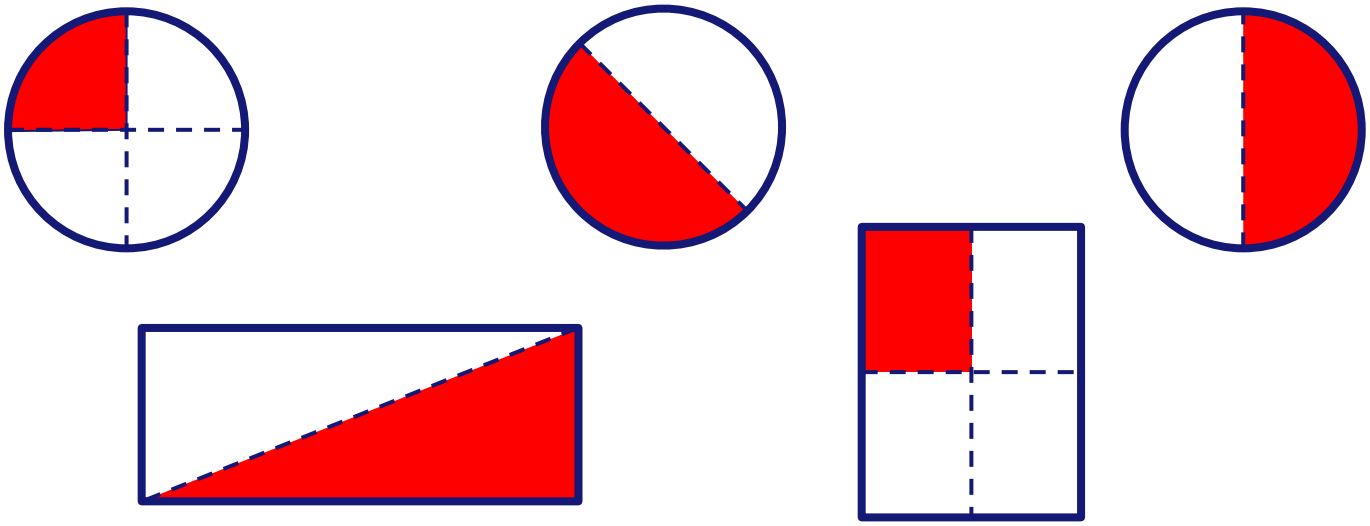

Clue: One of my quarters is shaded.

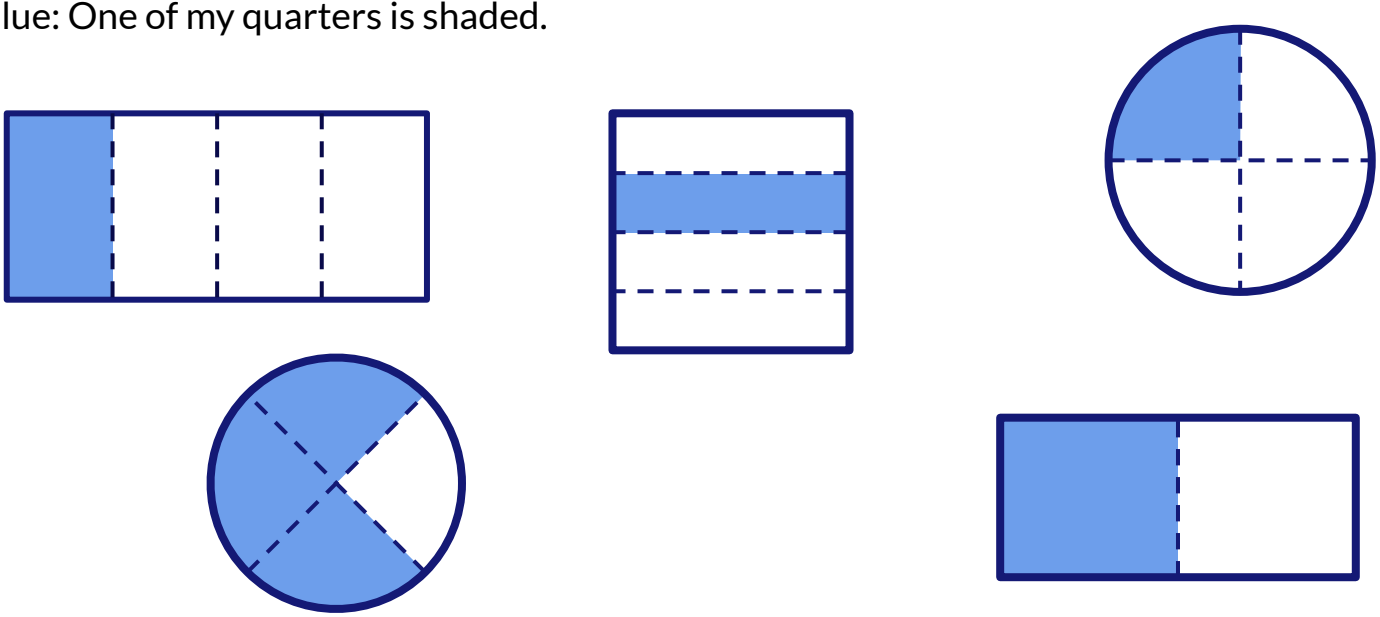

Would you rather have a quarter of a pizza or a half of same pizza? Why?

I would rather have a _____ of a pizza because

_____.