NAME _____

SplashLearn

Number Closest to the Fact of 8

Check the number that is closest to the given fact of 8.

5 × 8	29	41	55	35
2 × 8	15	20	25	30
6 × 8	30	50	40	60
10 × 8	51	59	71	79
8 × 8	45	70	65	50