Parts of a Whole

For each of the following shapes, how much of the whole does the shaded area represent?

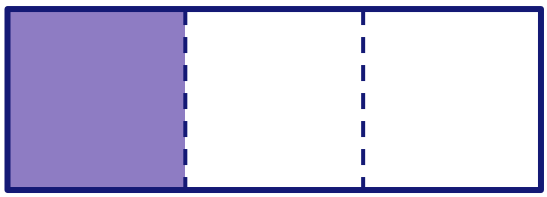

_____ of a whole

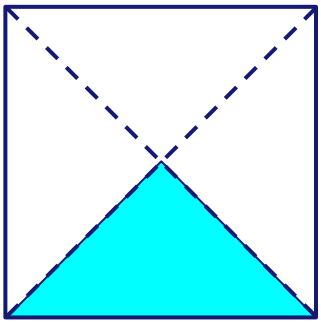

_____ of a whole

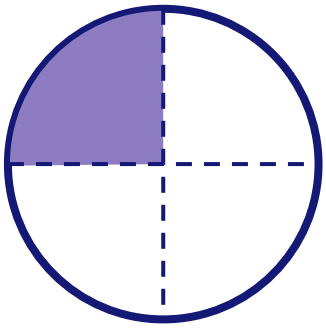

_____ of a whole

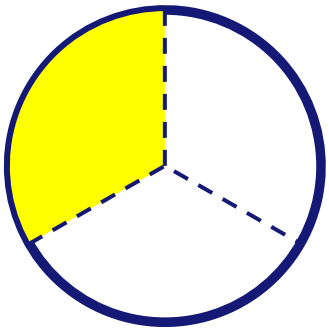

_____ of a whole

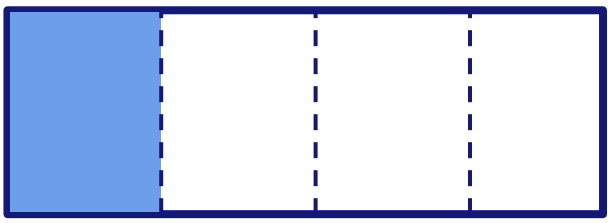

_____ of a whole

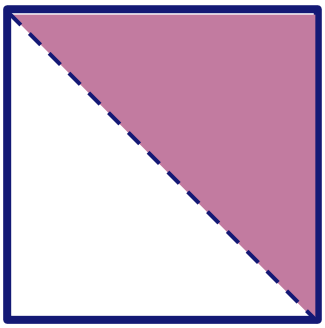

_____ of a whole