Number Bonds (B)

All the dots have fallen off the butterfly's wings. In how many ways can we put them back together?

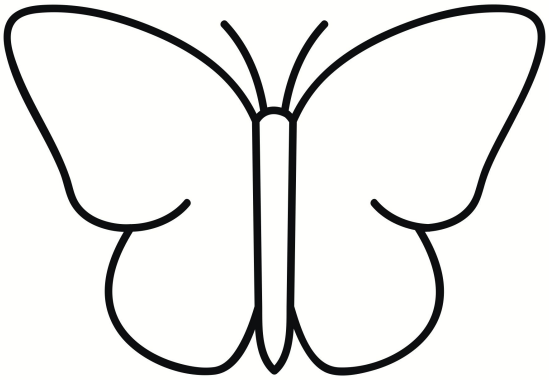

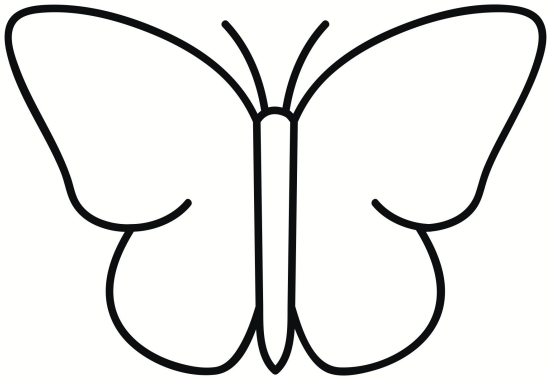

3

Draw and color 3 dots in all.

and make

and make

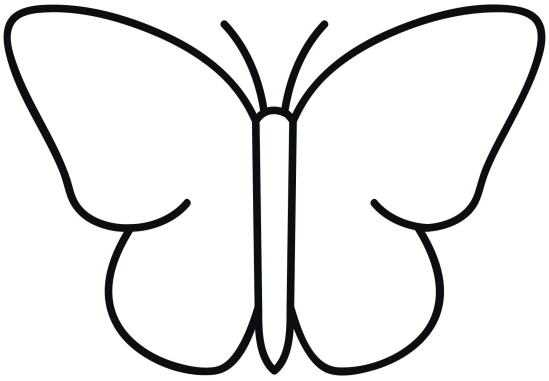

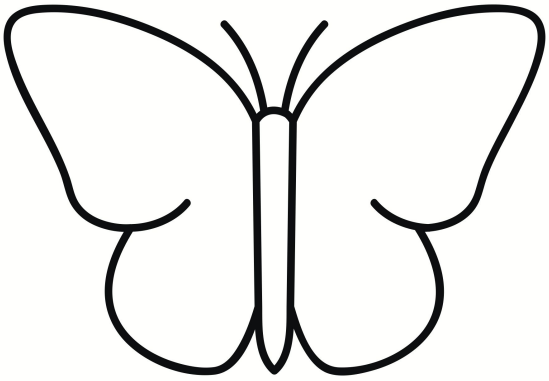

4

Draw and color 5 dots in all.

and make

and make