NAME _____

SplashLearn

Mark and Shade to Represent Fraction

Mark the given fraction and shade its parts to represent it.

$\frac{1}{4}$ $\frac{2}{8}$ $\frac{4}{5}$

$\frac{1}{2}$ $\frac{5}{6}$ $\frac{3}{4}$