NAME

SplashLearn

Match the Fractions

Match the food left on the left to its respective fraction.

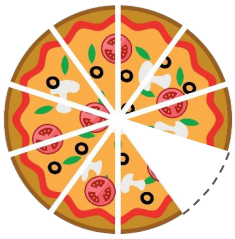

$\frac{3}{4}$

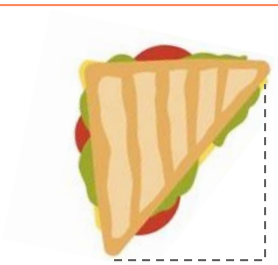

$\frac{9}{10}$

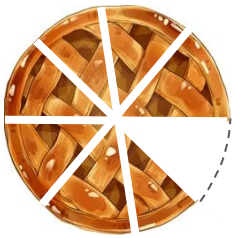

$\frac{1}{2}$

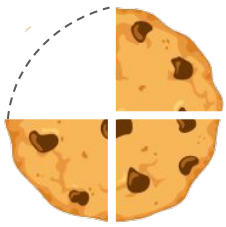

$\frac{7}{8}$