NAME _____

SplashLearn

Measuring Straws

Use the ruler to find the length of the given objects and fill in the blanks.

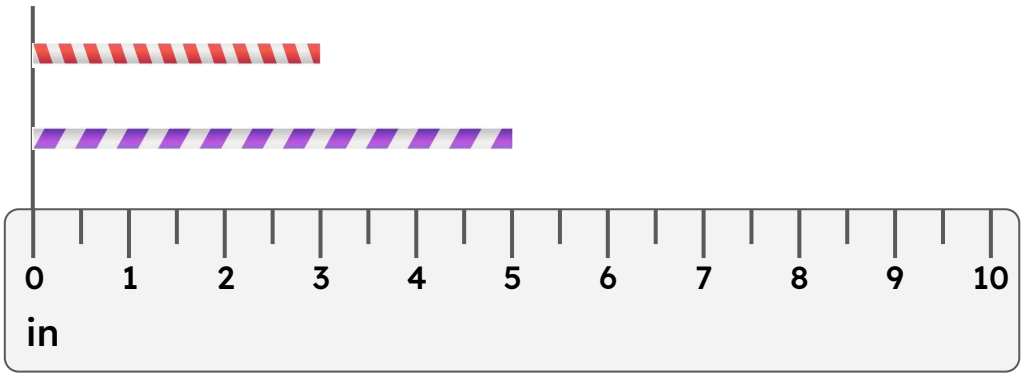

The red straw is shorter than the purple straw by ____ inches.

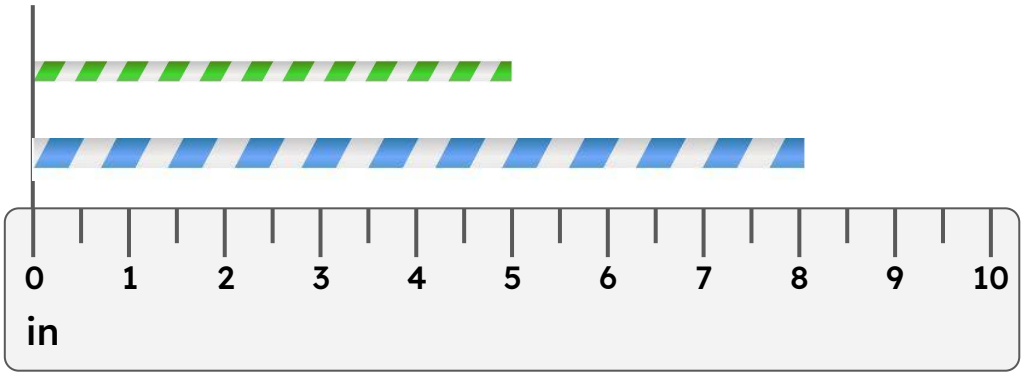

The blue straw is taller than the green straw by ____ inches.

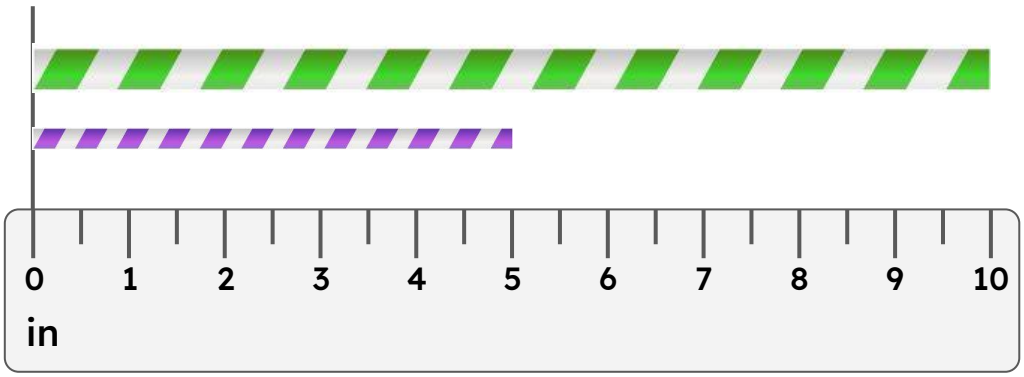

The purple pencil is shorter than the green straw by ____ inches.