Minutes Past/To (B)

Look at the position of the hands in each clock and fill in the blanks.

1

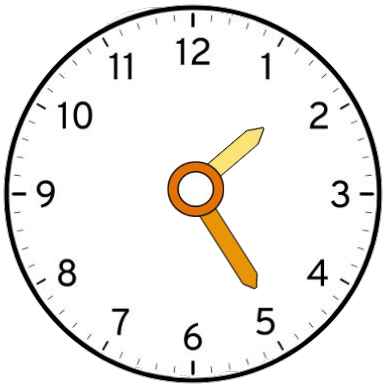

25 _____ 1

2

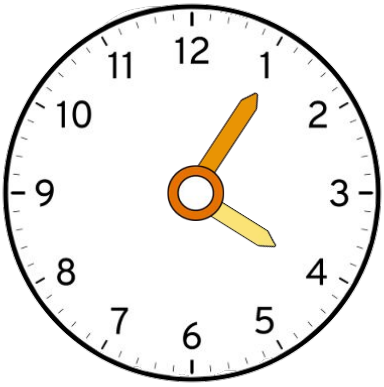

5 _____ 4

3

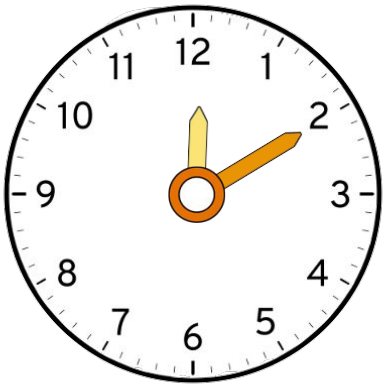

10 _____ 12

4

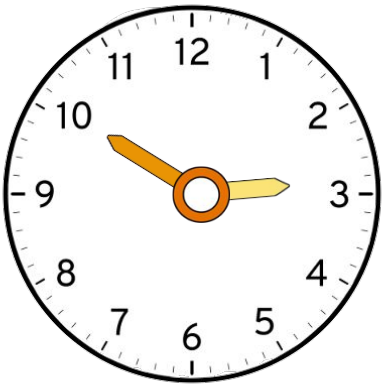

10 _____ 3

5

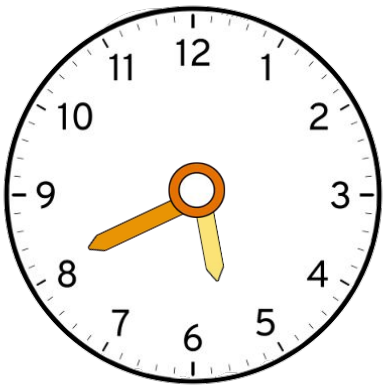

20 _____ 6

6

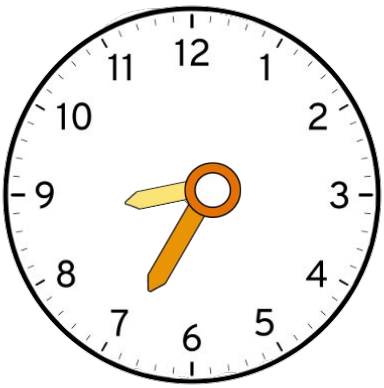

25 _____ 9