Let's Find the Missing Number

Complete the addition statement.

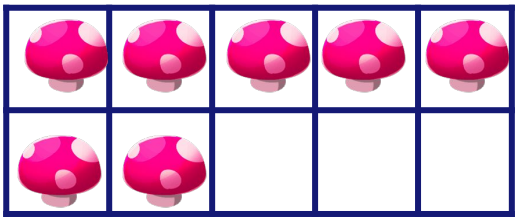

5 + ☐ = 7

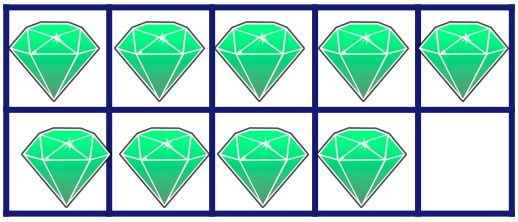

4 + ☐ = 9

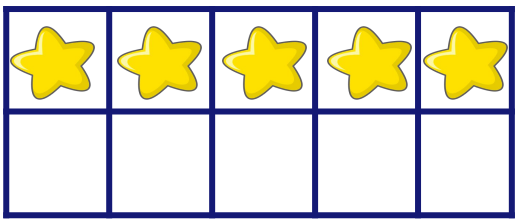

3 + ☐ = 5

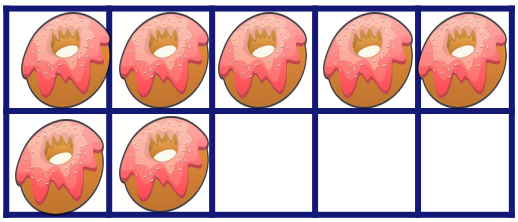

4 + ☐ = 7

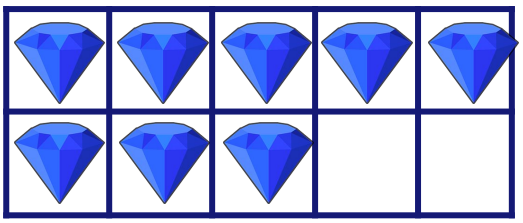

5 + ☐ = 8