NAME

SplashLearn

Identify the Decimal

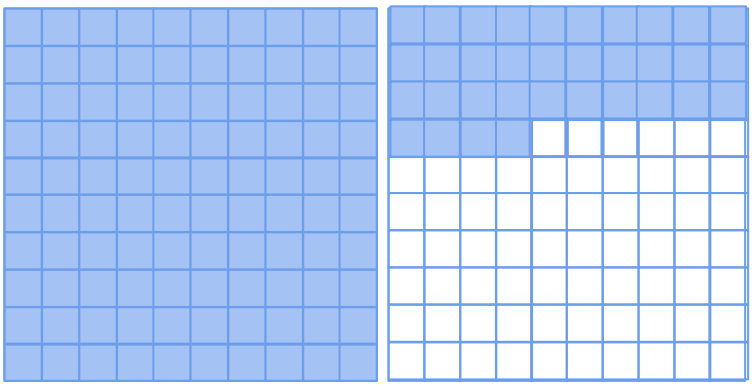

Circle the decimal that each model represents.

0.34 0.24

1.34 1.24

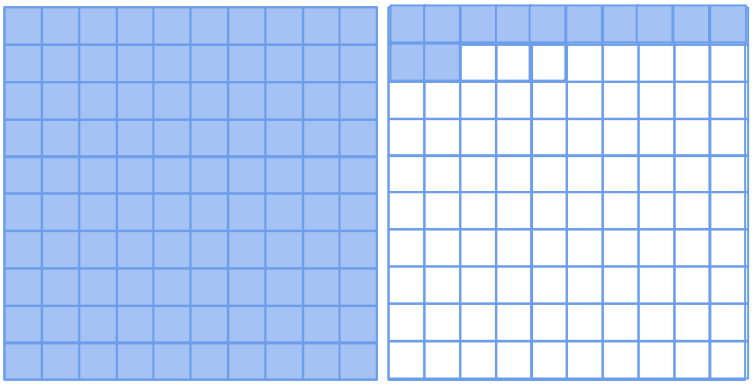

1.2 0.12

0.02 1.12

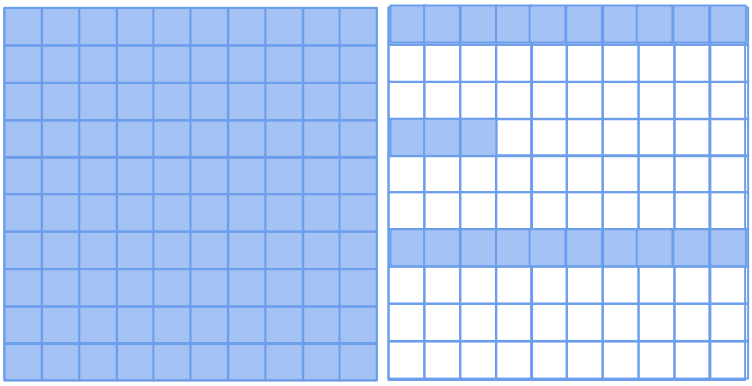

1.23 1.13

1.03 1.33