Multiply Using Arrays

Write a multiplication expression for the given array and hence find the total number of objects in the array.

1

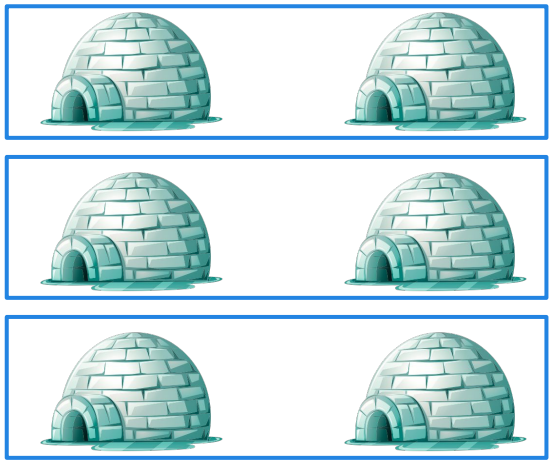

☐ × ☐ = ☐

2

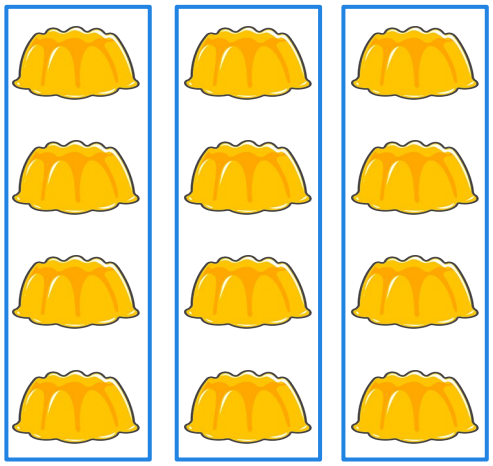

☐ × ☐ = ☐

3

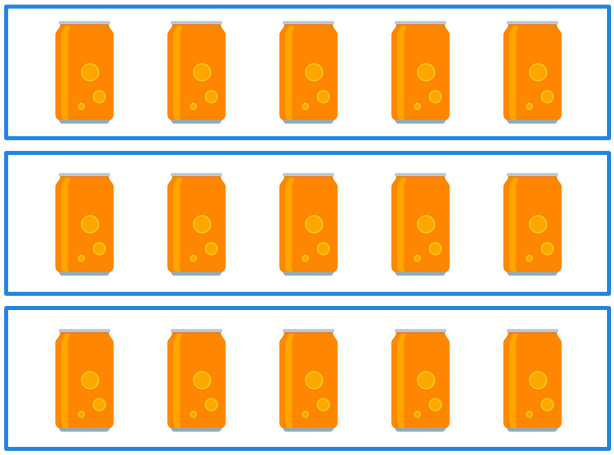

☐ × ☐ = ☐