Order Fractions

Order the fractions in ascending/descending order.

$\frac{1}{5}$ $\frac{3}{5}$ $\frac{4}{5}$ $\frac{2}{5}$

$\square < \square < \square < \square$

$\frac{9}{9}$ $\frac{3}{9}$ $\frac{6}{9}$ $\frac{8}{9}$

$\square > \square > \square > \square$

$\frac{1}{5}$ $\frac{1}{4}$ $\frac{1}{2}$ $\frac{1}{7}$

$\square < \square < \square < \square$

$\frac{2}{4}$ $\frac{2}{5}$ $\frac{2}{2}$ $\frac{2}{9}$

$\square > \square > \square > \square$

$\frac{6}{3}$ $\frac{6}{9}$ $\frac{6}{6}$ $\frac{6}{8}$

$\square < \square < \square < \square$