Hour and Minute Hand

Look at the position of the hands in each clock and answer the questions.

4

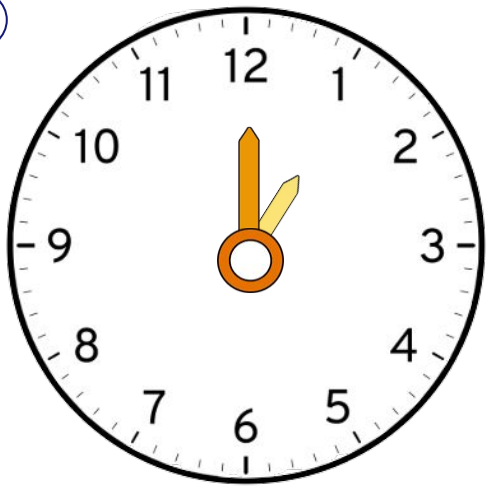

Hour hand is at

Minute hand is at

5

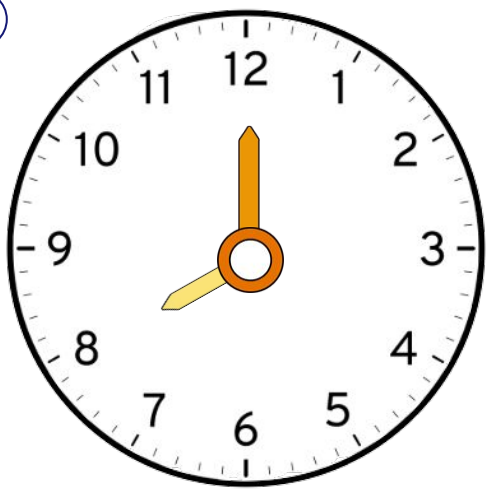

Hour hand is at

Minute hand is at

6

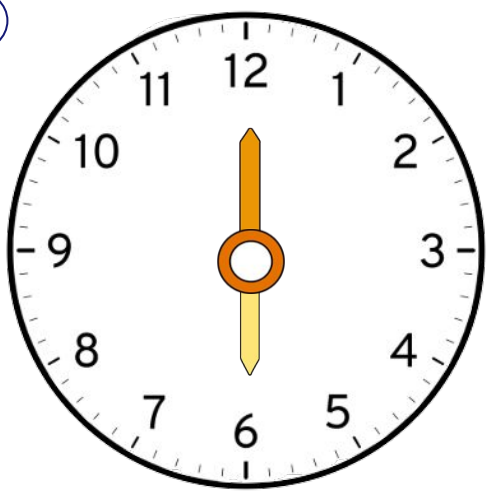

Hour hand is at

Minute hand is at