Quarters and Half Past (B)

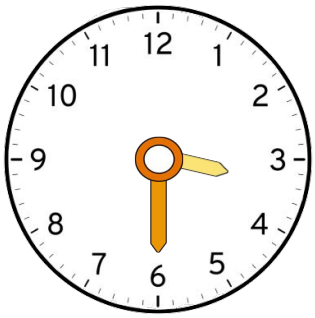

Match the clocks to the time they are showing.

Quarter past 2

03:30

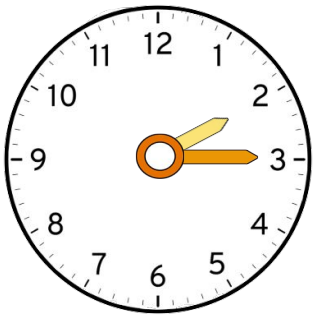

Half past 3

02:15

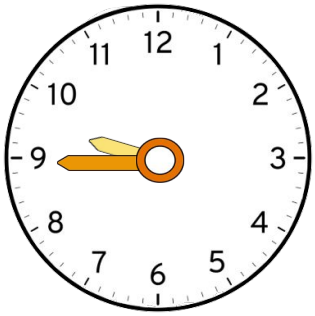

Quarter past 1

09:45

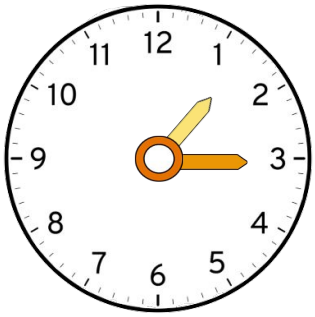

Quarter to 10

01:15