Guess the Time (A)

Match the clocks to the time they are showing.

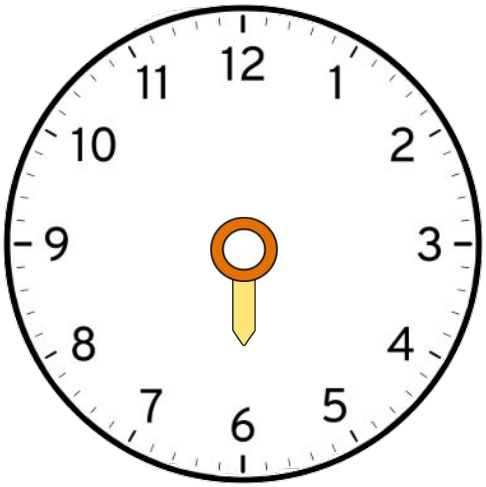

Almost 10

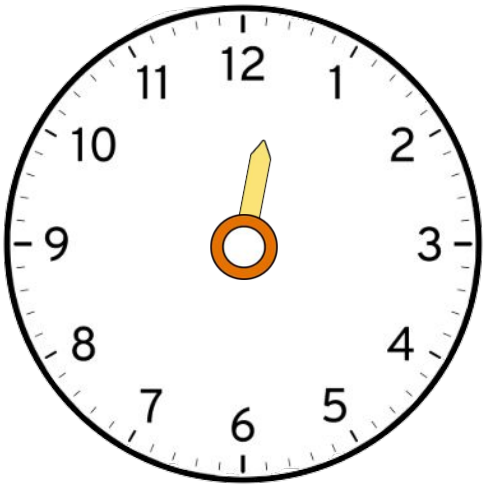

6 o'clock

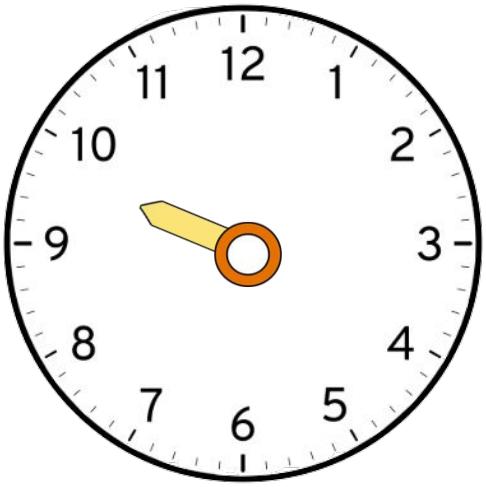

Little past 12