# Add Using Place Value Chart

Represent the numbers on the place value chart to find the sum.

423 + 53 = ☐

| | Hundreds | Tens | Ones |
|---|---|---|---|
| 423 | | | |
| 53 | | | |
| | ☐ hundreds | ☐ tens | ☐ ones |

114 + 670 = ☐

| | Hundreds | Tens | Ones |
|---|---|---|---|
| 114 | | | |
| 670 | | | |
| | ☐ hundreds | ☐ tens | ☐ ones |