Multiplication expression

Fill in the blanks and hence write a multiplication expression.

4

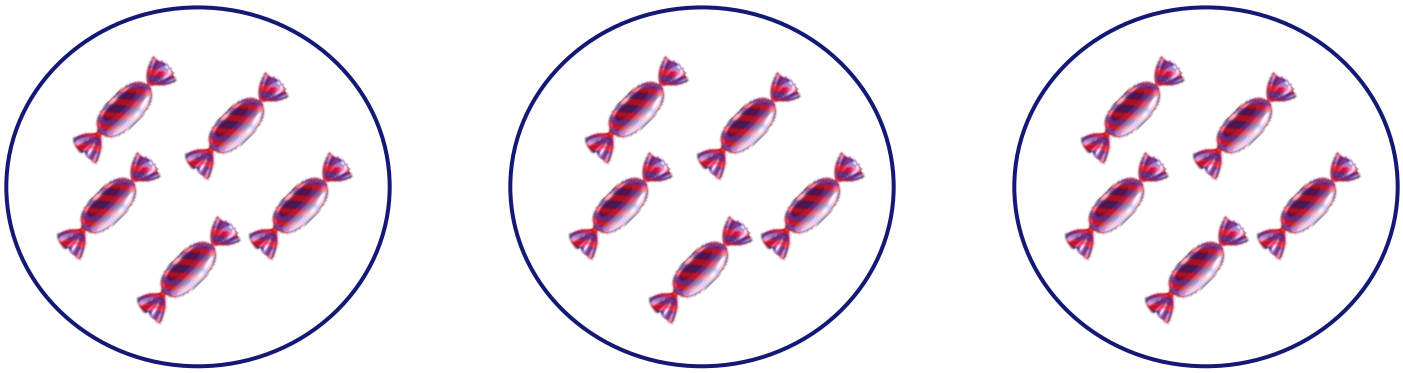

_____ times _____ = ☐ × ☐

5

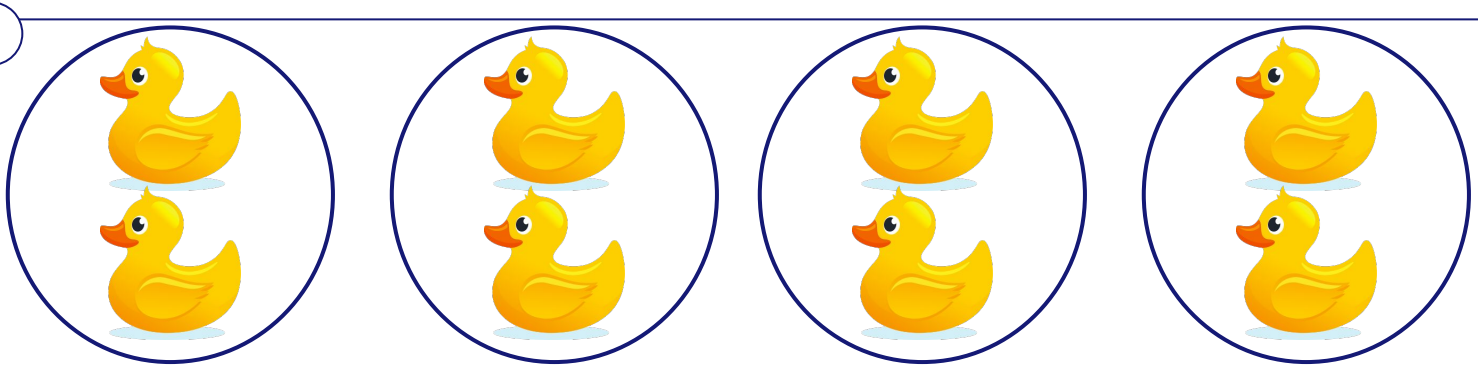

_____ times _____ = ☐ × ☐

6

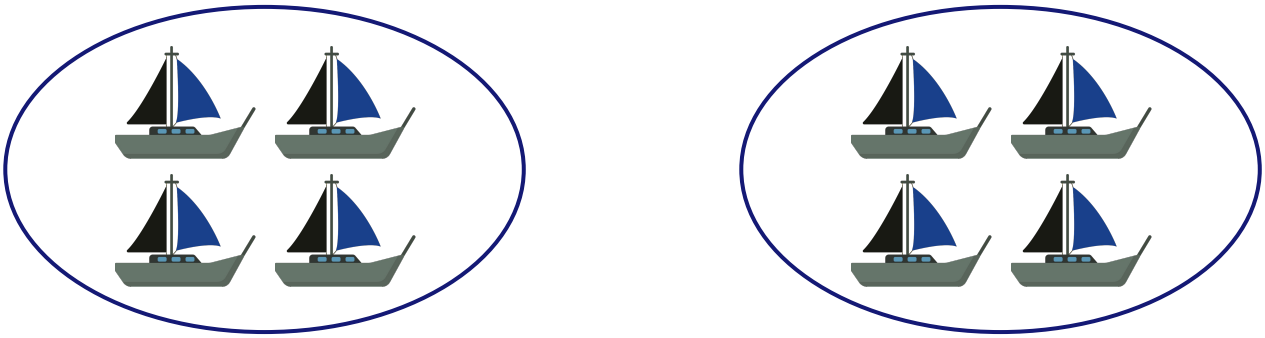

_____ times _____ = ☐ × ☐