Equal Groups

Fill in the blanks to represent the equal groups as shown.

4

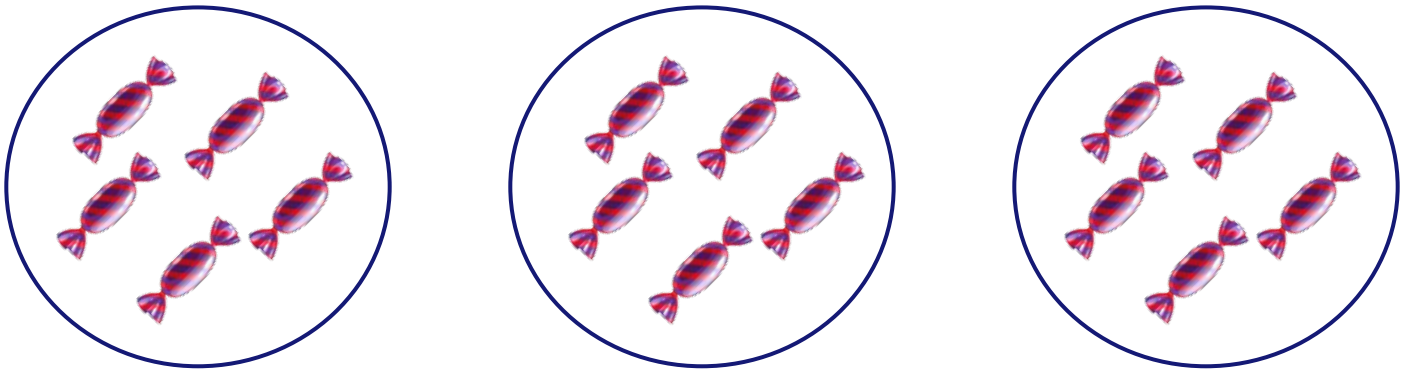

_____ groups of _____ candies each.

5

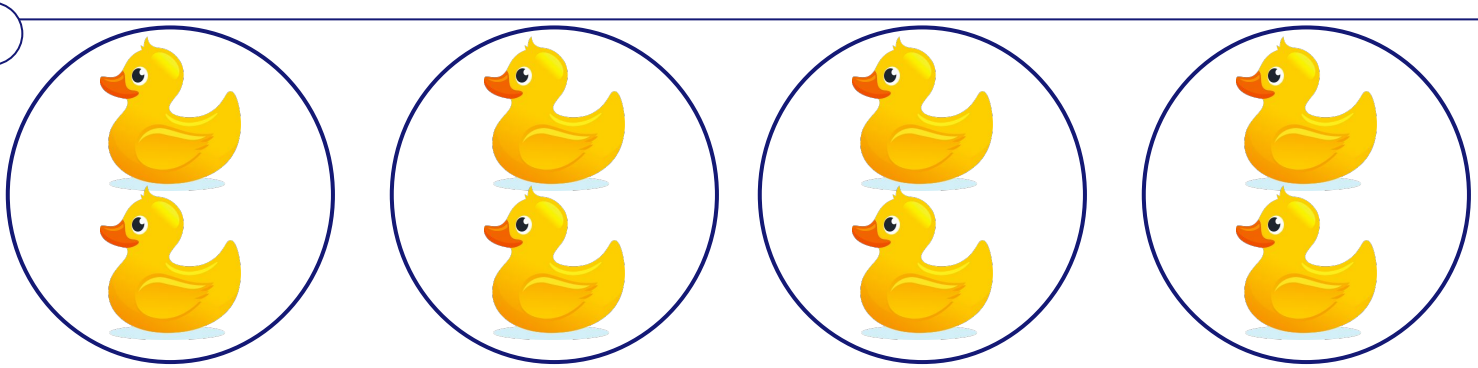

_____ groups of _____ ducks each.

6

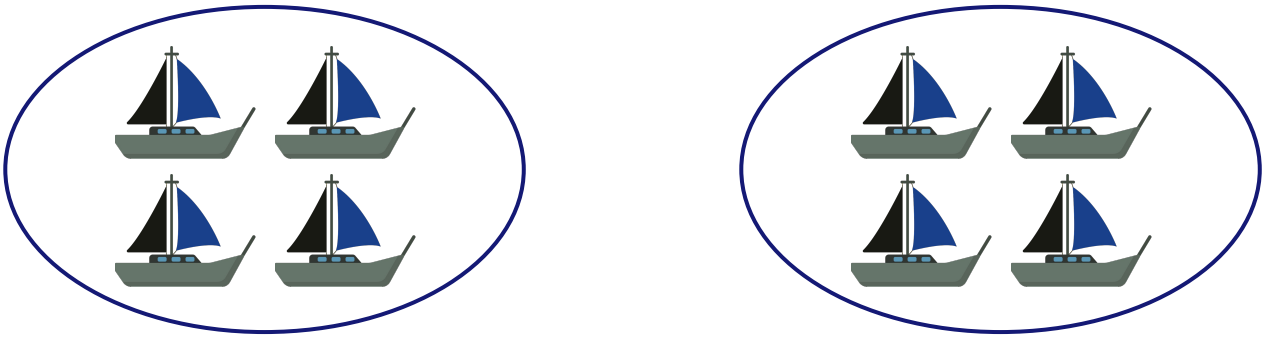

_____ groups of _____ boats each.