# Arrays

For the given array of objects, count and write the number of rows and columns.

1

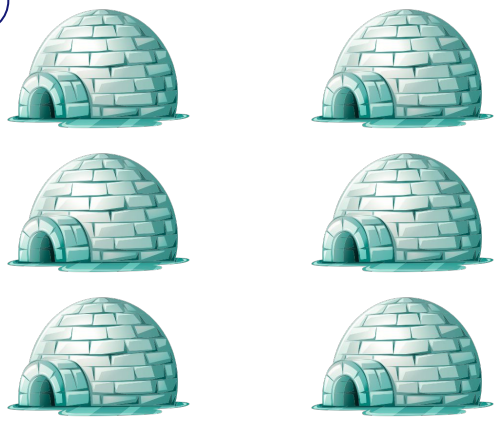

Number of rows = _____

Number of columns = _____

2

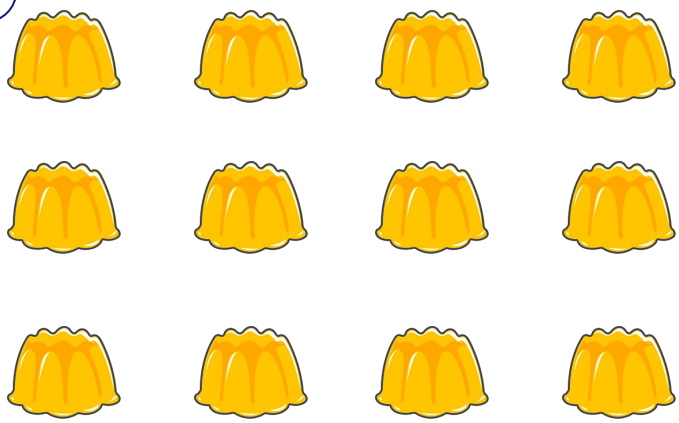

Number of rows = _____

Number of columns = _____

3

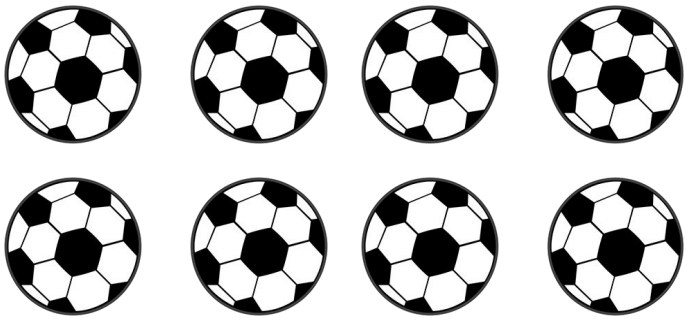

Number of rows = _____

Number of columns = _____