NAME _____

SplashLearn

Shade to Represent Fraction

Shade the given models to represent the given fractions.

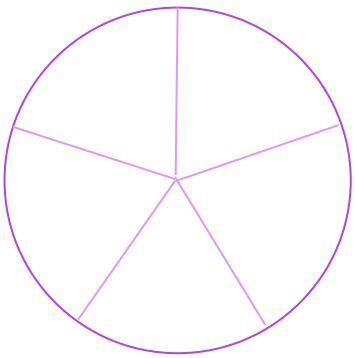

$\frac{4}{5}$

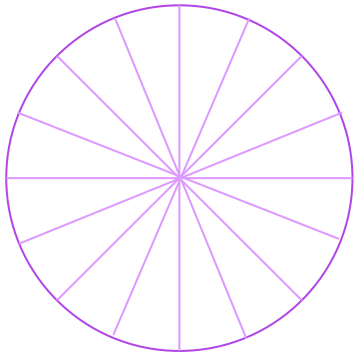

$\frac{7}{16}$

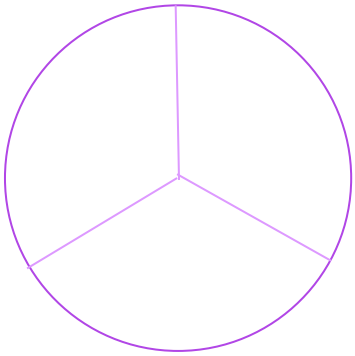

$\frac{1}{3}$

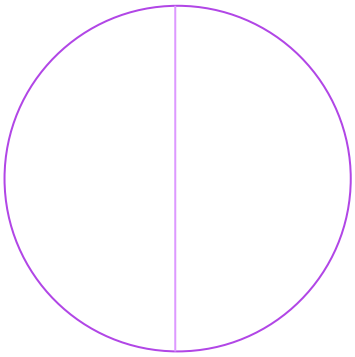

$\frac{2}{2}$

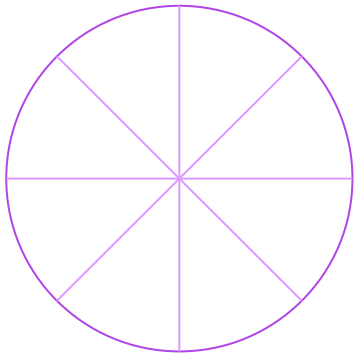

$\frac{6}{8}$

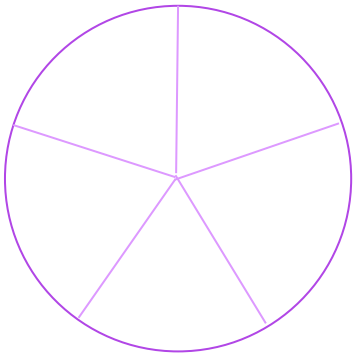

$\frac{2}{5}$