Multiplication

Write a multiplication expression for the given picture and find the product.

1

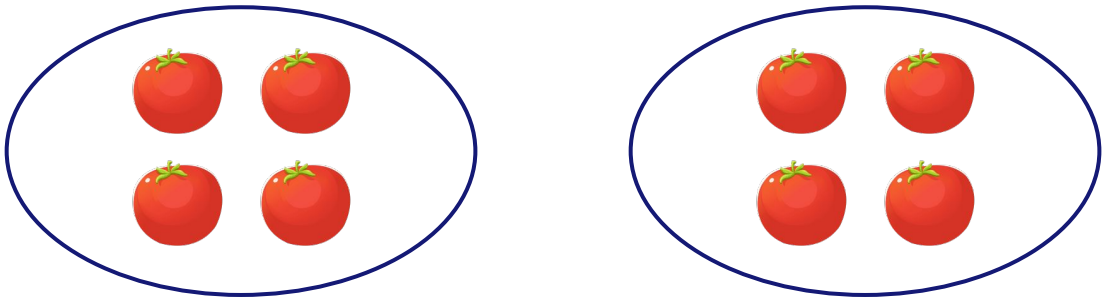

☐ × ☐ = ☐

2

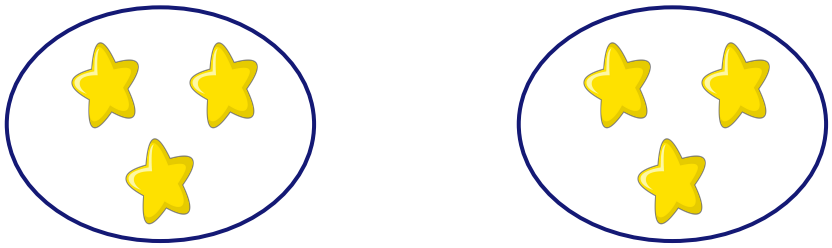

☐ × ☐ = ☐

3

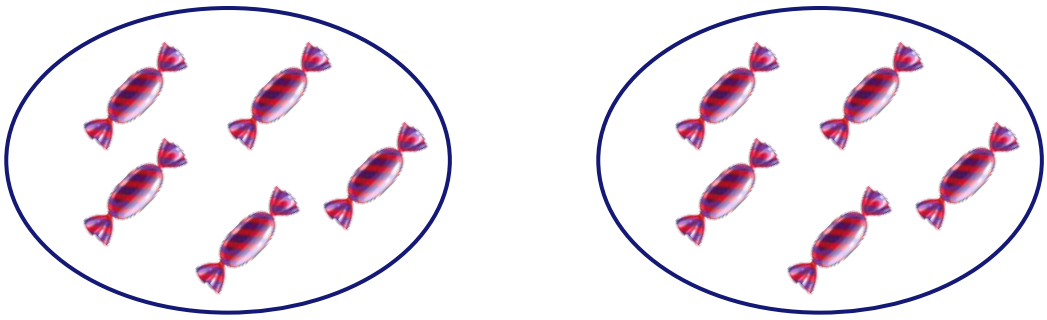

☐ × ☐ = ☐