Let's Find the Missing Number

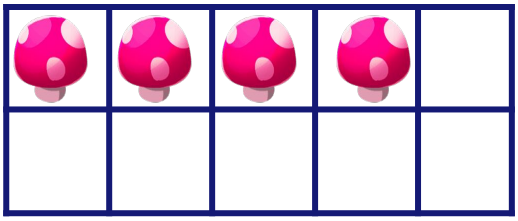

Use the frame to solve the subtraction problem. Cross out the objects to find the missing number.

4 – ☐ = 2

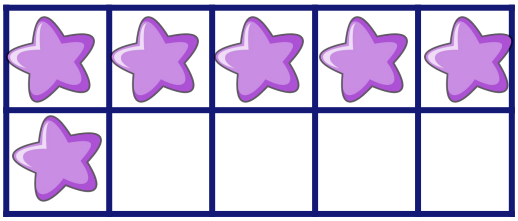

6 – ☐ = 3

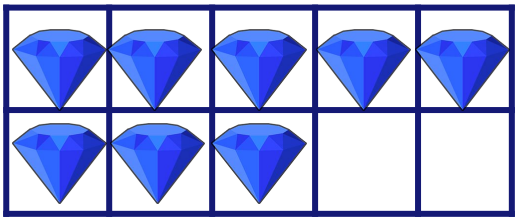

8 – ☐ = 7

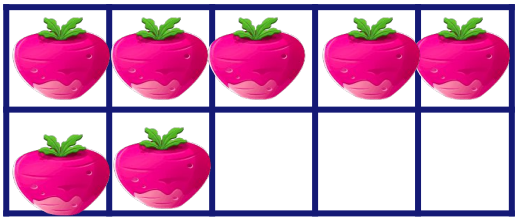

7 – ☐ = 3

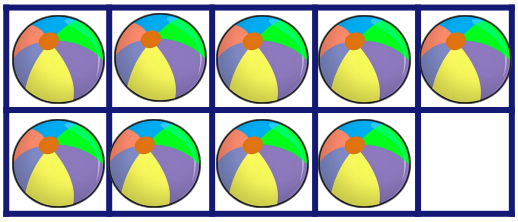

9 – ☐ = 4