Let's Subtract

Complete the subtraction sentence.

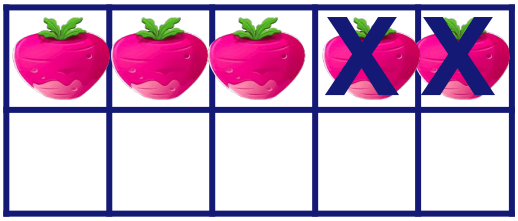

____ – ____ = ____

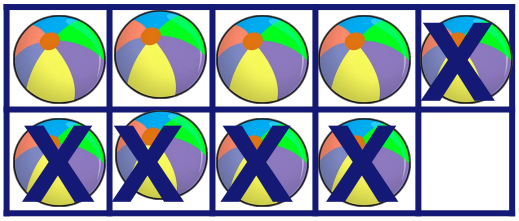

____ – ____ = ____

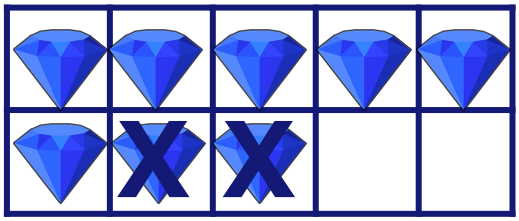

____ – ____ = ____

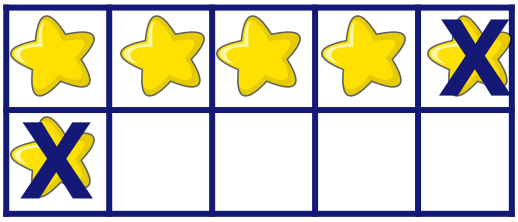

____ – ____ = ____

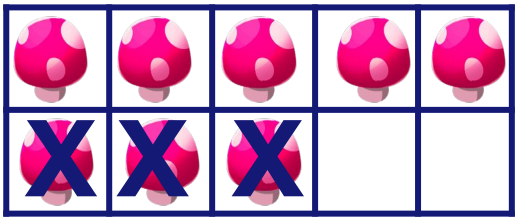

____ – ____ = ____