NAME

SplashLearn

Verify the Mixed Number

Verify if the given mixed number is represented correctly on the model.

Mixed number	Mixed Number Model	Verify
$2\frac{33}{100}$	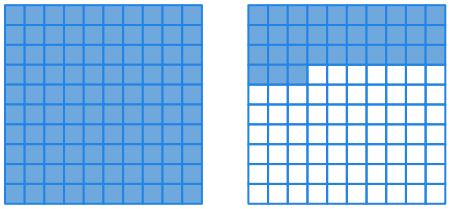	
$1\frac{6}{8}$	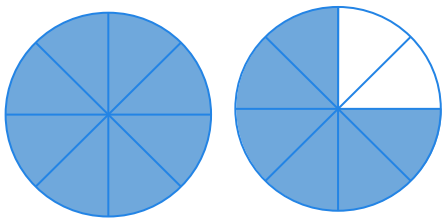	
$3\frac{1}{3}$	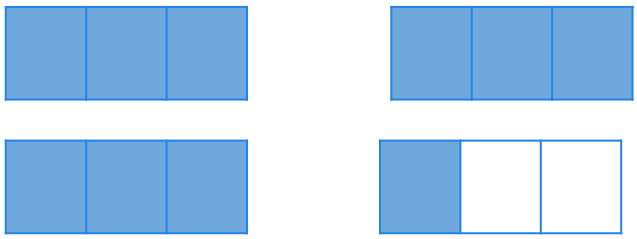	
$2\frac{6}{10}$	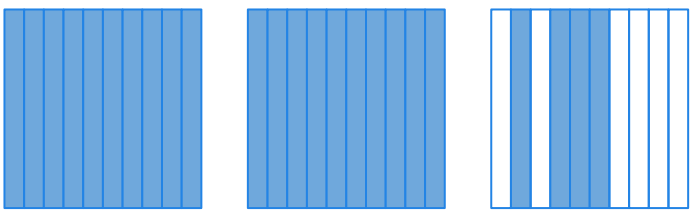	